A remark on Pascal's Triangle

Chaim Goodman-Strauss
National Museum of Mathematics
chaimgoodmanstrauss@gmail.com

arXiv:2405.13060v2 [math.HO] 26 May 2024

Abstract

Through a series of elementary exercises, we explain the fractal structure of Pascal's triangle when written modulo p using a weak form of an 1852 theorem due to Kummer [2]: A prime p divides $\frac{n!}{i!j!}$ if and only if there is a carry in the addition $i + j = n$ when written in base p.

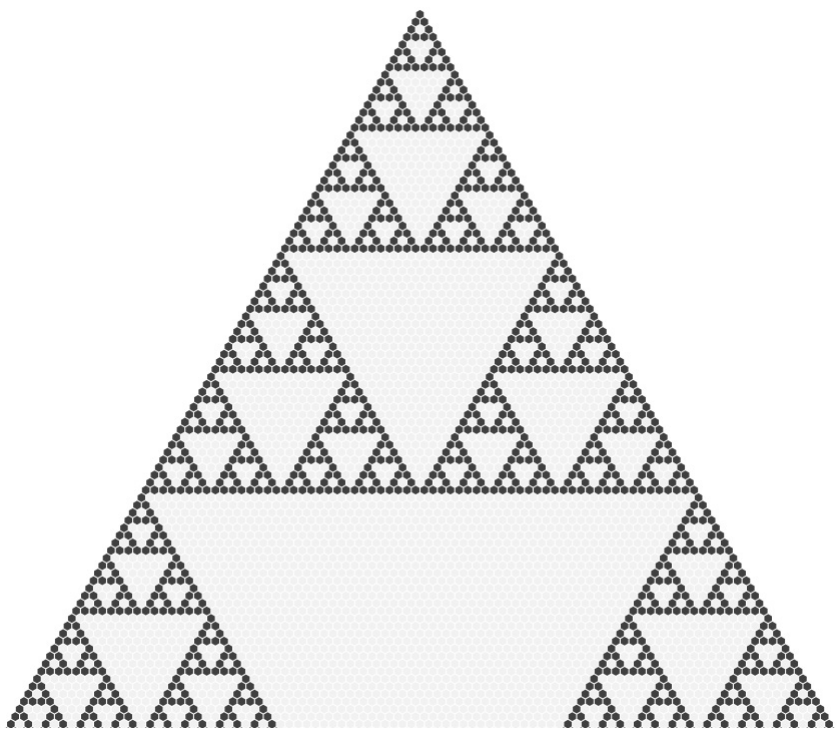

Centuries before Blaise Pascal (1623-1662), Pascal's Triangle was already known to Yang Hui杨辉三角 (1238-1298), Jia Xian 贾宪 (1010-1070) and Al-Karaji ابو بكر محمد بن الحسن الكرجى (c. 953 – c. 1029). These mathematicians and countless other since have shown how these numbers are amazingly useful with many remarkable properties.[1] We are curious how a pattern like this one can appear just by marking which numbers in the triangle are even and which are odd:

You are likely familiar with the basic rule defining Pascal's Triangle: Beginning from a row of all 0's (which we ignore) and a single 1, the entries on each successive row are the sums of the neighbors above them. We'll start another way around, defining coordinates on the triangle, and a formula for the value at each

[1] See Lecture 2 of D. Fuchs and S. Tabachnikov's wonderful *Mathematical Omnibus* [2], from which we learned of Kummer's theorem and its proof, just one of many such riches in the lecture and book. In that lecture the authors give another proof of self-similarity of Pascal's triangle written modulo p. See also [1] for another take on many of the same essential observations presented here. Please let me know if there are further sightings!

coordinate. The theorem below asserts that this formula satisfies the rule, and so really does give values for Pascal's Triangle — you'll have to prove the theorem is true though!

We can measure the position of an entry by its coordinates n, i and j, where $n = i+j$ and these are *natural numbers*,[2] that is, $n, i, j \in \mathbb{N} := \{0, 1, 2, \dots\}$. The row is measured by n; the NW-SE diagonals are counted by i and the NE-SW diagonals are counted by j. For example, the shaded entry is on the $n = 6$th row, on the $i = 2$nd NW-SE diagonal, and the $j = 4$th NE-SW diagonal. If we define the entry at n, i and j to be $\binom{n}{i} := \binom{n}{j} := \frac{n!}{i!\ j!}$, these are the famous binomial coefficients, worthy of many long sets of notes. Most importantly, $\frac{n!}{i!\ j!}$ is the coefficient of $x^i y^j$ in the expansion of $(x+y)^n$. This is also the number of ways to divide n distinct things into two piles, an "x" pile with i things in it, and a "y" pile with j things in it, as well as the number of ways to choose i out of n things and ignore the other j of them.

Exercise For given $n, i, j \in \mathbb{N}$ with $n = i + j$, why are these numbers of ways to do things equivalent, and why does the formula correctly count them?

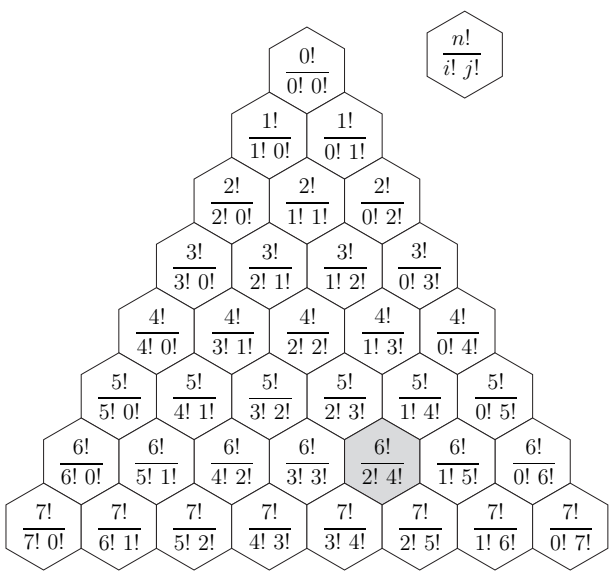

Exercise Look at the patterns in the coordinates along diagonals — those running NW-to-SE and then those running NE-SW — and along rows. Fill in the values of these entries in the first few rows. (0! is defined to be equal to 1. This makes sense for many reasons, not least of which that it makes sense for the values here.)

Check that a cell at position n, i, j has upstairs neighbors at $(n-1), (i-1), j$ and $(n-1), (i-1), j$, and prove that the binomial coefficients satisfy the rule defining Pascal's Triangle

Theorem 1 *For all $n, i, j \in \mathbb{N}$ with $n = i + j > 1$,* $\binom{n}{i} = \binom{n-1}{i} + \binom{n-1}{i-1}$.

[2]The *counting numbers* are $\{1, 2, 3, \dots\}$. The *integers*, usually denoted $\mathbb{Z}$, are defined as $\mathbb{Z} := \{\dots, -3, -2, -1, 0, 1, 2, 3\}$. The "whole" numbers usually are the counting numbers additionally including 0, but we must always specify what we mean by the "natural" numbers. Different authors and subcultures might or might not consider 0 a natural number. Sometimes I do; sometimes I don't. I try to say which always.

In other words, show

$$\frac{n!}{i!\ j!} = \frac{(n-1)!}{i!\ (j-1)!} + \frac{(n-1)!}{(i-1)!\ j!}$$

To see what is going on, test a few examples, such as

$$\frac{8!}{5!3!} = \frac{7!}{5!2!} + \frac{7!}{4!3!} \quad \text{or}$$

$$\frac{32!}{19!13!} = \frac{31!}{19!12!} + \frac{31!}{18!13!}.$$

This next theorem may seem obvious, but why is it true – why should *all* of the factors of $i!$ and $j!$ cancel out with factors of $n!$?

Theorem 2 *For all $n, i, j \in \mathbb{N}$ with $n = i + j$, $\binom{n}{i}$ is an integer.*

If you've completed the exercise above, then you provide a simple, but indirect proof of Theorem 2: $n!/i!j!$ counts whole numbers of things. But in a more hands on way, how might you begin from the assumption that $\binom{0}{0} = 1$ and $\binom{0}{k} = 0$ otherwise, and then use Theorem 1.

We are interested in Pascal's Triangle modulo p, for primes p, looking at the remainders of the entries when divided by p. For example, we could color the entries $\binom{n}{i}$ "white" if they are even (are 0 mod 2) or "black" if they are odd (are 1 mod 2). Equivalently, we could generate Pascal's Triangle, finding each entry by adding the values of the entries above, but only working modulo p.

Modulo 2, we only care whether numbers are $e$ven or od$d$. We have that $e + e = d + d = e$ and $e + d = d + e = d$.

This is a kind of "cellular automaton". Each cell depends on the states of the cells above it, and we can think of this as a movie of a row of cells changing over time: Each row is the movie frame after the row above it.

Exercise Fill in a couple of dozen rows of Pascal's Triangle mod 2 to see a pattern! (Or turn to figures on the next few pages.)

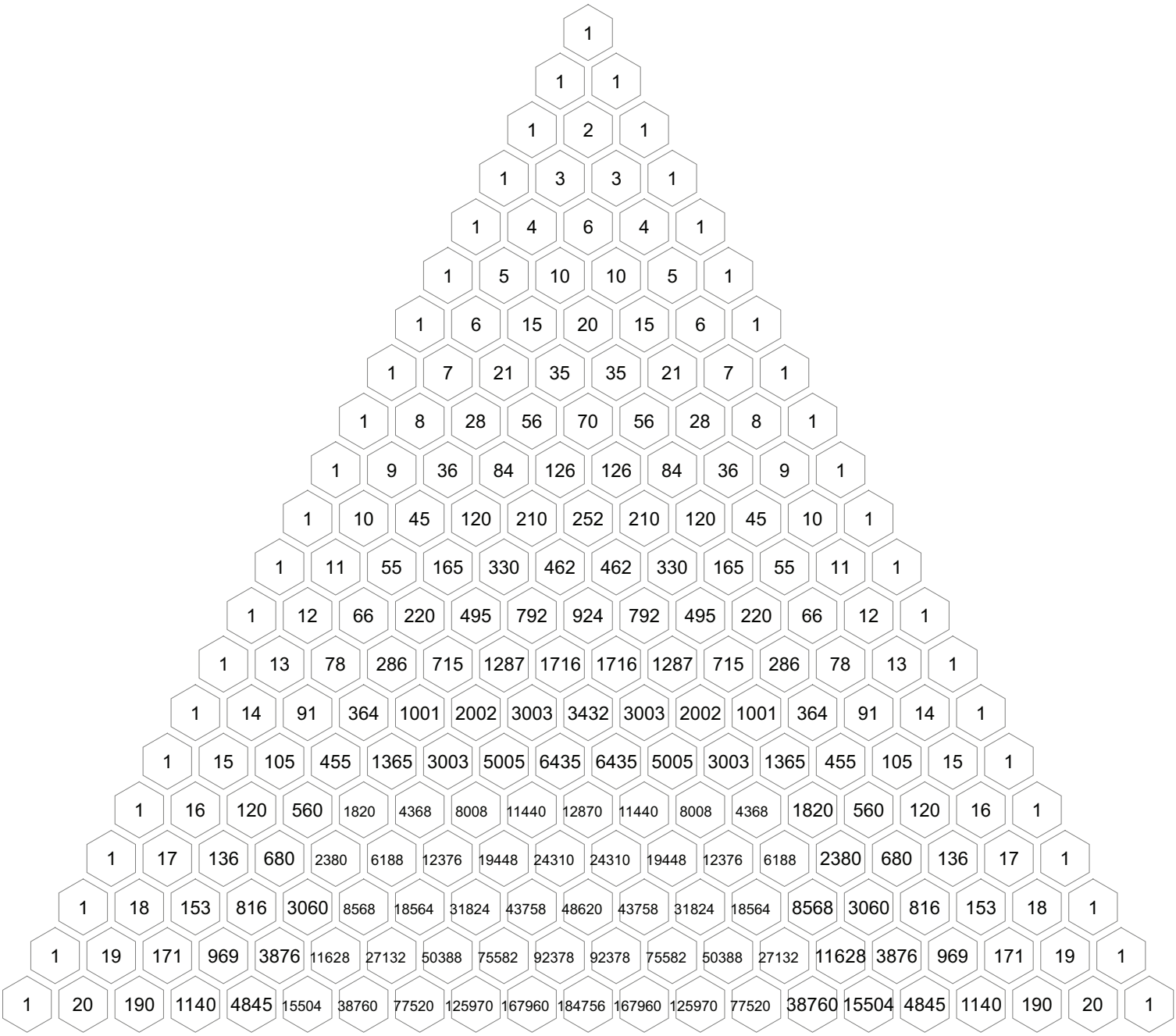

Exercise Fill in a couple of dozen rows of Pascal's Triangle mod 3, mod 5 etc, or write a program to do so. What is the rule for how these patterns are generated?

1
1 1
1 2 1
1 3 3 1
1 4 6 4 1
1 5 10 10 5 1
1 6 15 20 15 6 1
1 7 21 35 35 21 7 1
1 8 28 56 70 56 28 8 1
1 9 36 84 126 126 84 36 9 1
1 10 45 120 210 252 210 120 45 10 1
1 11 55 165 330 462 462 330 165 55 11 1
1 12 66 220 495 792 924 792 495 220 66 12 1
1 13 78 286 715 1287 1716 1716 1287 715 286 78 13 1
1 14 91 364 1001 2002 3003 3432 3003 2002 1001 364 91 14 1
1 15 105 455 1365 3003 5005 6435 6435 5005 3003 1365 455 105 15 1
1 16 120 560 1820 4368 8008 11440 12870 11440 8008 4368 1820 560 120 16 1
1 17 136 680 2380 6188 12376 19448 24310 24310 19448 12376 6188 2380 680 136 17 1
1 18 153 816 3060 8568 18564 31824 43758 48620 43758 31824 18564 8568 3060 816 153 18 1
1 19 171 969 3876 11628 27132 50388 75582 92378 92378 75582 50388 27132 11628 3876 969 171 19 1
1 20 190 1140 4845 15504 38760 77520 125970 167960 184756 167960 125970 77520 38760 15504 4845 1140 190 20 1

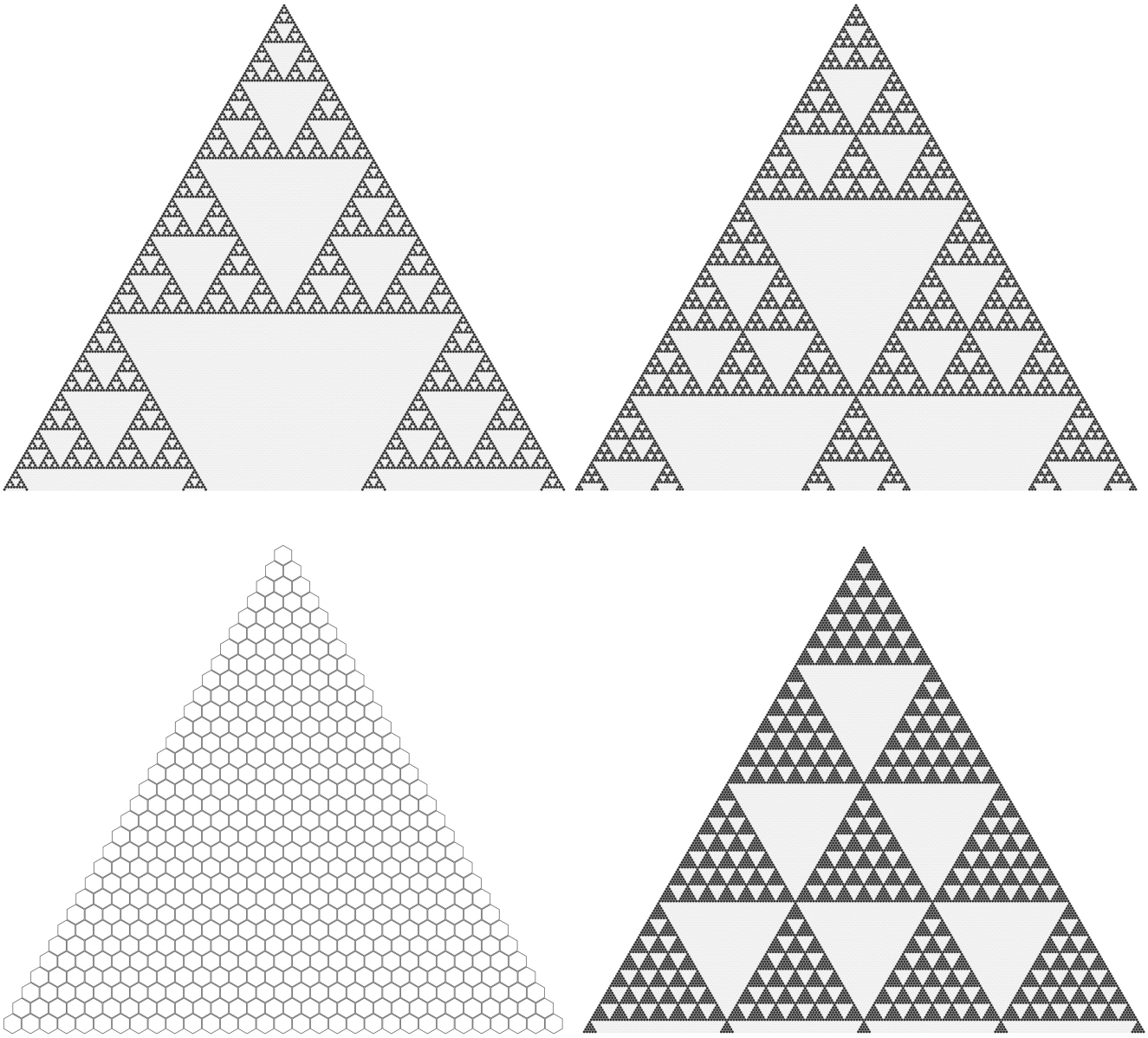

Two-hundred rows of cells are colored white if they are divisible by 2 (top left) or 3 (top right) or 7 (bottom right), and colored black otherwise. At bottom left, you can shade in thirty rows of cells mod 5: What should the pattern be?

(In the bottom right figure how many rows are needed before the next-sized white triangle appears?)

(What will the pattern be for composite numbers? For powers of primes?)

Place-value representations:

We are familiar with decimal representations such as $5342 = 5 \cdot 10^3 + 3 \cdot 10^2 + 4 \cdot 10^1 + 2 \cdot 10^0$, and for any integer $b > 1$ we can express counting numbers base b, as a sum of multiples of powers of b. For example, in base 7, $5342_7 = 5 \cdot 7^3 + 3 \cdot 7^2 + 4 \cdot 7^1 + 2 \cdot 7^0 = 1892_{10}$. Of course for base b, we only need $0, 1, ..., (b-1)$ as digits.

There is a simple procedure to find the digits of a number base b: Repeatedly divide by b; the remainders are the digits written in reverse order. For example:

$$\begin{aligned} 2932 &= 325 \cdot 9 + 7 \\ 325 &= 36 \cdot 9 + 1 \\ 36 &= 4 \cdot 9 + 0 \\ 4 &= 0 \cdot 9 + 4 \end{aligned}$$

Reading from bottom to top, this shows us that $2932_{10} = 4017_9$ (which you can verify). This works because $2932 = (((0 \cdot 9 + 4) \cdot 9 + 0) \cdot 9 + 1) \cdot 9 + 7 = 4 \cdot 9^3 + 0 \cdot 9^2 + 1 \cdot 9 + 7$.

Exercise Try out a zillion examples, in all kinds of bases. Check your work, converting back into base 10.

For a number n written in base b, we'll call the digits of n as ... n_2, n_1, n_0, which take values from 0 to $b-1$. That is, $n = ... + n_2 b^2 + n_1 b^1 + n_0$.

A lemma *In base $b \in \mathbb{N}$, the kth digit n_k of n is*

$$n_k = \left\lfloor n/b^k \right\rfloor - b \cdot \left\lfloor n/b^{k+1} \right\rfloor$$

where $\lfloor x \rfloor$ is the floor function, returning the greatest integer not larger than x.

Try out some examples to see if you agree with this, and get some intuition. Then supply a proof.

Here is a nice theorem. Experiment with examples to see how it works. We'll prove it in a few steps.

Theorem 3 *Let p be a prime number and let n be an integer. Let N be the sum of the digits of n written in base p. Then the number of factors of p in $n!$ is exactly*

$$(n - N)/(p - 1).$$

Exercise As a check how many factors of 5 are there in 132! ? What is 132 written in base 5? For both of these questions, you would like to know, from 1 to 132, how many multiples of 5 there are, how many multiples of 5^2 there are, how many multiples of 5^3 there are, etc.

Exercise How many factors of 7 are there in 365! ? Make up and work out more examples!

Another lemma *The number of factors of a prime p in $n!$ is*

$$\lfloor n/p \rfloor + \lfloor n/p^2 \rfloor + \lfloor n/p^3 \rfloor + \dots.$$

The terms of this series are eventually 0. As always, try several examples. (From [1] we learned that Adrien-Marie Legendre presented this lemma in 1808.)

Why is the lemma true? Suppose that written in base p, $n = b_k b_{k-1} \ldots b_1 b_0$. (In other words, there are $k+1$ digits, $b_k, b_{k-1}, \ldots, b_1, b_0$ and $n = b_k p^k + \ldots b_1 p^1 + b_0$.)

How many numbers from 1 to n are divisible by p? (each contributing a factor of p to $n!$)

How many numbers from 1 to n are divisible by p^2? (each contributing another factor of p to $n!$.) Etc.

The largest power of p that divides $n!$ is p^k. How many numbers from 1 to n are divisible by p^k? (each contributing another factor of p to $n!$.)

All together, what is the relationship between the digits of n base p and the number of factors of p in $n!$? (Did we use that p is prime?)

Let's put our two lemmas together and prove Theorem 3. Let N be the sum of the digits of n written in base p, a prime. The first lemma gives us a formula for each digit, which we can use to produce a formula for N.

$$\begin{aligned} N &= \textstyle\sum_{k=0}^{\infty} \left\lfloor \frac{n}{p^k} \right\rfloor - p \cdot \left\lfloor \frac{n}{p^{k+1}} \right\rfloor \\ &= \left\lfloor \frac{n}{p^0} \right\rfloor + (1-p) \textstyle\sum_{k=1}^{\infty} \left\lfloor \frac{n}{p^k} \right\rfloor \\ &= n + (1-p) f \end{aligned}$$

where f is the number of factors of p in $n!$. Solving for f, we have the theorem.

Addition

Remind yourself how to add, especially in another base. In base 7, for example, our digits are 0,1,2,3,4,5 and 6, and we carry whenever our total is bigger than 6. Add this base 7:

$$\begin{array}{rl} & 253_7 \\ + & 415_7 \\ \hline \end{array}$$

Hopefully you have 1001_7 as your answer, with three carries. (You can, and should, check your work by converting your work to base 10.)

Exercise Try out some more addition problems in different bases, and check your work base 10.

How does addition change the *total* of the digits? In the example $253_7 + 415_7 = 1001_7$, we begin with a total of $2+5+3+4+1+5$ in our digits, but end up with only $1+1$, a decrease of 18. Why 18?

Each carry takes a total of 7 from the digits and replaces it with a 1, decreasing the total by 6, and there are three carries.

More generally, working base b, how many carries when we add $i+j$ to get n? Can you prove this theorem?

Theorem 4 *Let N, I and J be the sums of the digits of n, i and j written in base b. Let c be the number of carries of $n = i + j$ in base b. Then $c = (I + J - N)/(b - 1)$.*

Is it obvious, or not, that this formula for c is never negative? (Why is $(I + J - N)$ always non-negative? Why is the sum of digits of I and J always at least that of N?)

Now you can put these pieces together to prove:

Theorem (Kummer, 1852) *Let p be prime and i, j and $n = i + j$ be natural numbers. The number of factors of p in $\dfrac{n!}{i!\,j!}$ is the number of carries in $i + j = n$ written in base p.*

Where and how do we use that p is prime in this theorem? Can you find a correct theorem for composite numbers p?

Carries in Pascal's Triangle

How do we get the fractal pattern in Pascal's Triangle modulo 2, or modulo any prime p?

Let's work in binary from this point forward, but keep your eye on how this will work for any prime base.

We want to understand which cells are to be colored white— which values of $n!/i!j!$ are even. Kummer's theorem tells us these are precisely those that have at least one carry in the binary addition of $i + j = n$.

Which binary additions have a carry? The sum $1 + 1$ equals 0, carry 1. The only other carries are if we are already carrying something else. For example, add this:

$$\begin{array}{r} 1011 \\ +\ 1001 \\ \hline \end{array}$$

The right most sum 1+1 yields 0, carrying a 1. In the 2's place, we have 1+0, plus the carried 1, yielding 0, again carry 1. This carrying stops, because we now are adding 0+0, plus the carried 1, yielding 1 with no carry. Let's call a carry a *stopping carry* if it stops, if there is not a carry to in the place-position to the left. So the carry in the 4's position is a stopping carry in the example we just saw.

In fact

Lemma *Suppose there is a carry in a binary sum. Then in the place position of any stopping carry, the sum will be* $0 + 0 = 1$ *with a carried* 1.

To prove this lemma, a stepping stone kind of theorem, just check: If there is a carry at all, could any *other* sum be a stopping carry?

Since every carry stops, every sum that has a carry has a place position with values 0 for i and j and 1 for n. Let's call these place positions "special" and these will be the positions we will pay attention to, because if *any* place position is "special" for n, i and j, then the cell in that position in Pascal's Triangle will be colored white.

Exercise Which sums have carries, and where are the stopping carries? Which place positions have values 0 for i and j and 1 for n and are "special".

- $\begin{array}{r} 10010 \\ +\ \ 1100 \\ \hline \end{array}$
- $\begin{array}{r} 111 \\ +\ \ 1 \\ \hline \end{array}$
- $\begin{array}{r} 1101 \\ +\ 1001 \\ \hline \end{array}$
- $\begin{array}{r} 10101010 \\ +\ 10010010 \\ \hline \end{array}$

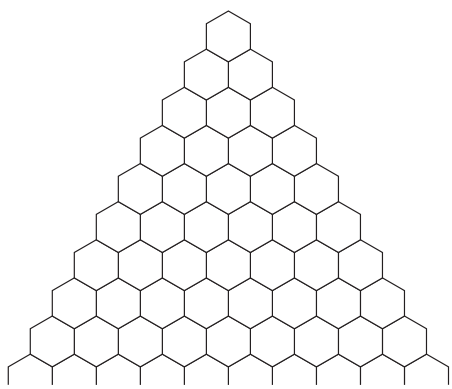

Exercise In binary, in Pascal's Triangle, label the rows and the two families of diagonals.

We are interested in the pattern of carries in Pascal's Triangle mod 2. If there are any carries, there are special places and so we will consider those.

Exercise What cells could have their 1's place be special?

This is a trick question, because it is impossible for i and j to be 0 in the 1's place and n to be 1 in the 1's place.

Exercise What cells in could be have their 2's place be special? What fraction of cells are special in this place?

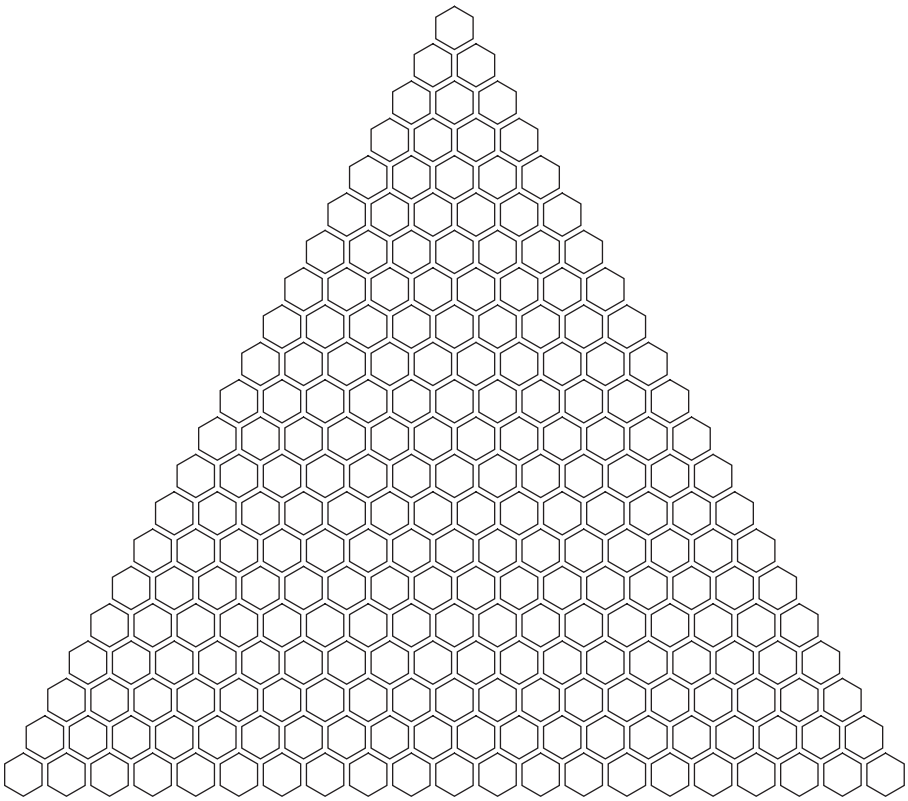

Let's color this in, shading in the cells that *aren't* special. First, n must have a 1 in its 2's place: In binary, n must be of the form $\cdots **1*$. Shading out the cells that aren't of this form will produce some horizontal stripes, which you can shade in here:

Similarly, you can shade out the cells that aren't of the right form for i and j. These must have a 0 in their 2's place for the cell to be special in the 2's place, and if *either* of them don't the cell *isn't*. Shading out the cells that don't have a 0 in the 2's place of i produces diagonal stripes, marching NW-to-SE. Shading out the cells that don't have a 0 in the 2's place of j produces diagonal stripes, marching NE-to-SW. Only the cells that are not in any of these shaded out stripes, will satisfy all three conditions on the 2's place.

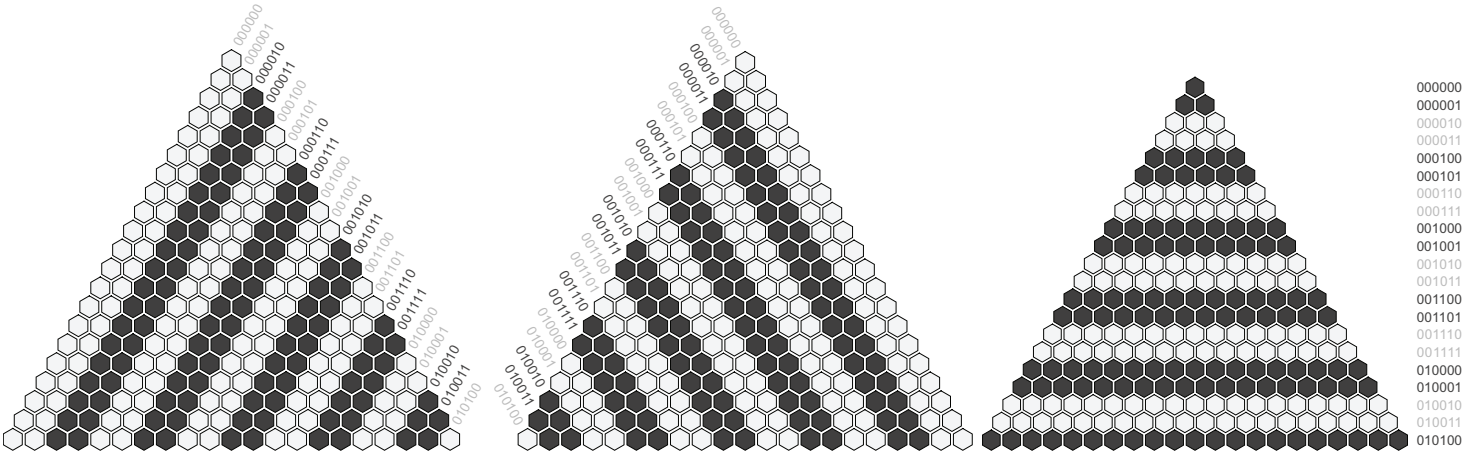

Exercise Which cells in Pascal's Triangle are special in the 4's place? (Where and how wide are the stripes that eliminate special cells?) What fraction of cells are special in the 4's place?

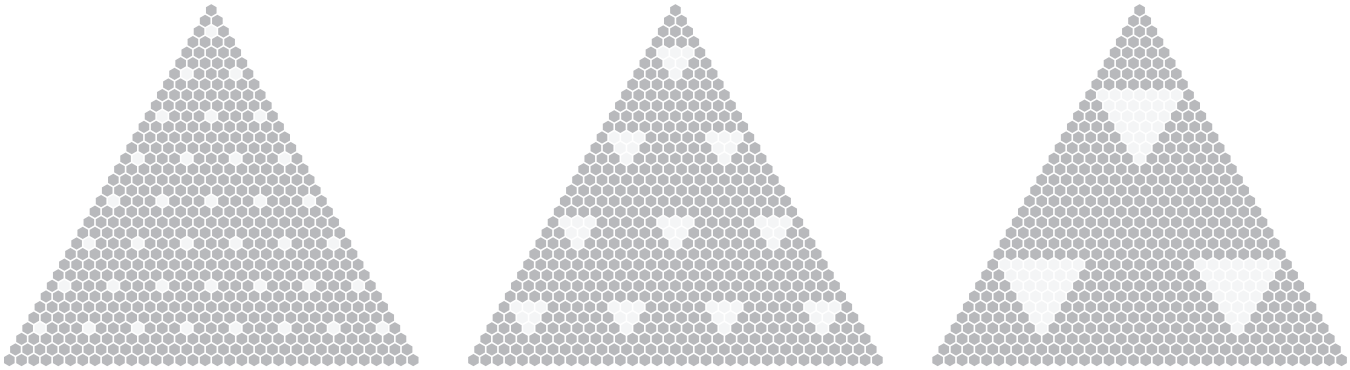

Exercise Which cells in Pascal's Triangle are special in the 8's place? The 16's? Etc?

Exercise Which cells in Pascal's Triangle are special in *some* place?

We can now describe the fractal structure in Pascal's triangle modulo 2: It is the union of lattices of triangles, each lattice being the intersection of stripes. These correspond to the locations $n!/i!j!$ in the Pascals triangle in which, for some place position, i and j have a bit 0 and n has a bit 1, in other words for the locations in which there is a carry in the binary addition $i + j = n$. In turn, these are precisely the values $n!/i!j!$ that are even.

Exercise How does this generalize for other primes?

References

[1] A.S. Fraenkel and A. Kontorovich *The Sierpiński sieve of Nim-varieties and binomial coefficients". Combinatorial Number Theory: in Celebration of the 70th Birthday of Ronald Graham* (Landman, Nathanson, Nesetril, Nowakowski and Pomerance eds.) Berlin, Boston: De Gruyter, 2007, pp. 209-228. https://doi.org/10.1515/9783110925098.209
https://sites.math.rutgers.edu/∼alex/files/Sierpinski.pdf

[2] D. Fuchs and S. Tabachnikov *Mathematical Omnibus: Thirty Lectures on Classic Mathematics*, American Mathematical Society (2007), Providence.

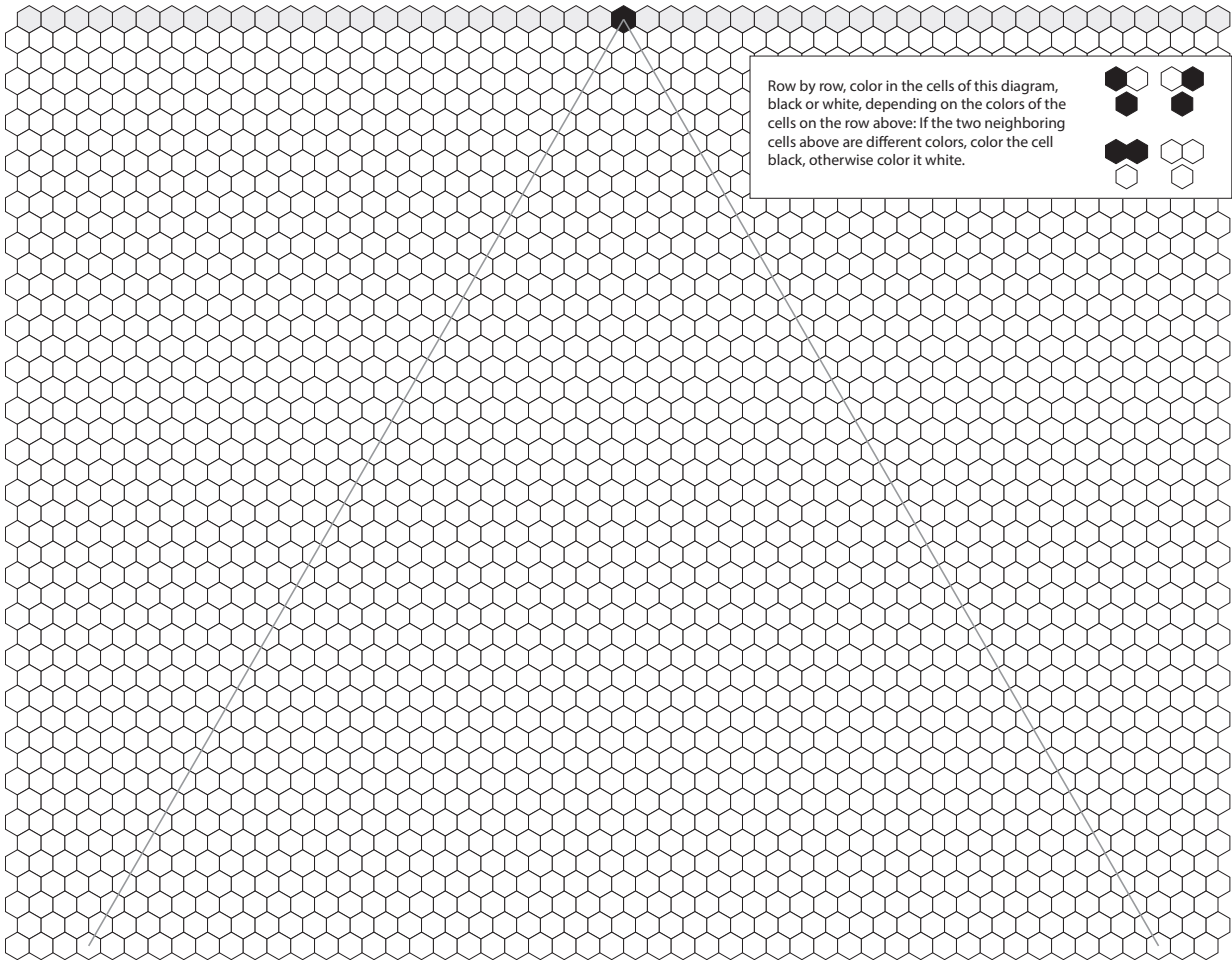

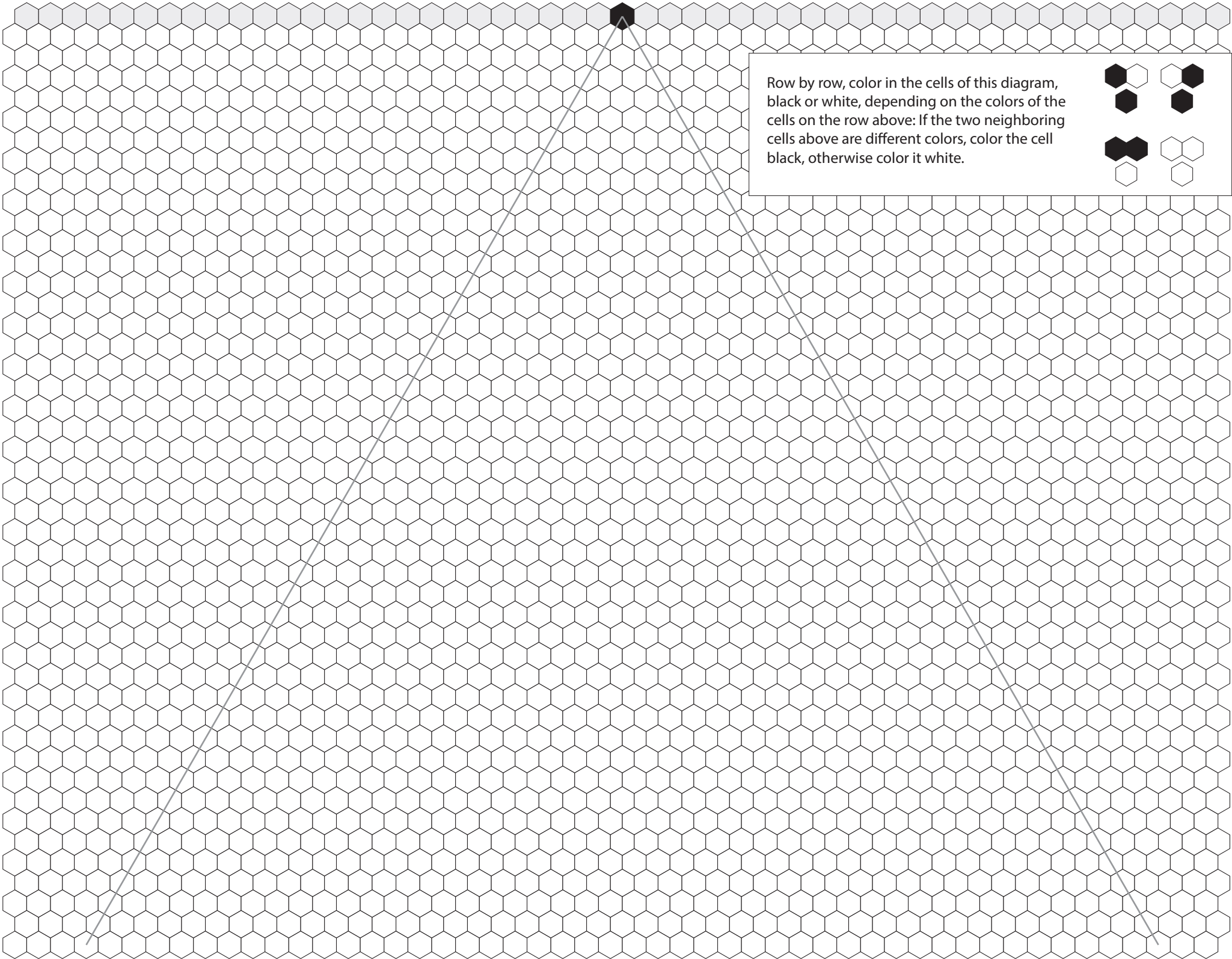

Row by row, color in the cells of this diagram, black or white, depending on the colors of the cells on the row above: If the two neighboring cells above are different colors, color the cell black, otherwise color it white.

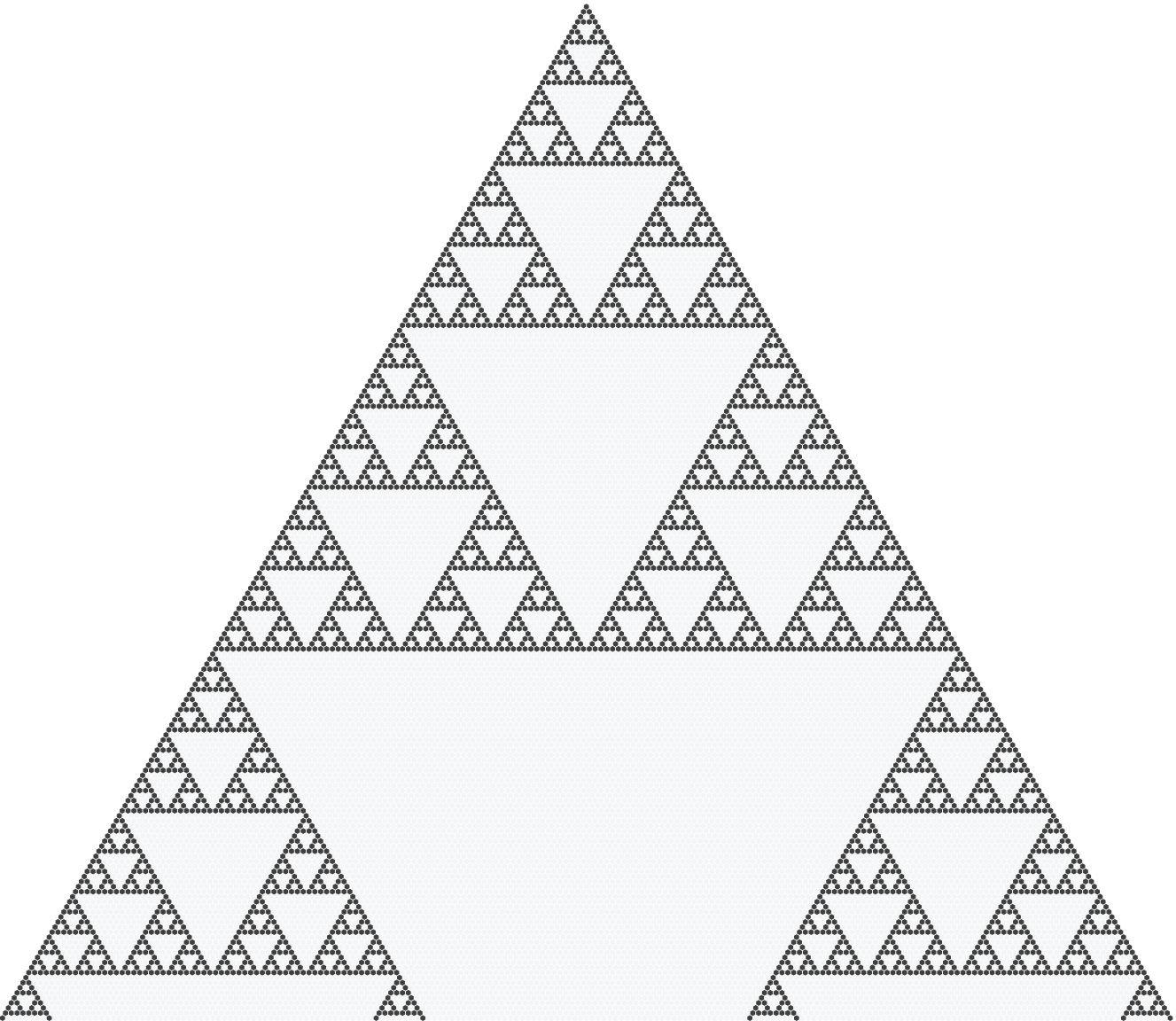

Row by row, color in the cells of this diagram, black or white, depending on the colors of the cells on the row above: If the two neighboring cells above are different colors, color the cell black, otherwise color it white.