Stabbing Pairwise Intersecting Disks by Four Points

Paz Carmi
Department of Computer Science, Ben-Gurion University of the Negev, Israel
carmip@cs.bgu.ac.il

Matthew J. Katz
Department of Computer Science, Ben-Gurion University of the Negev, Israel
matya@cs.bgu.ac.il

Pat Morin
School of Computer Science, Carleton University, Canada
morin@scs.carleton.ca

arXiv:1812.06907v4 [cs.CG] 9 Jul 2019

Abstract

Following the seminal works of Danzer (1956, 1986) and Stachó (1965, 1981), and the recent result of Har-Peled et al. (2018), we study the problem of stabbing disks by points. We prove that any set of pairwise intersecting disks in the plane can be stabbed by four points. Our proof is constructive and yields a linear-time algorithm for finding the points.

2012 ACM Subject Classification Theory of computation/Randomness, geometry and discrete structures/Computational geometry

Keywords and phrases Disks in the plane, Helly-type theorems

1 Introduction

Let D be a set of pairwise intersecting disks in the plane. We say that a set S of points in the plane *stabs* D if the intersection of every disk of D with S is nonempty, i.e., every disk of D contains a point of S. The problem of stabbing disks with as few points as possible has attracted the attention of mathematicians for the past century.

The famous Helly's theorem states that if every three disks in D have a nonempty intersection, then all disks in D have a nonempty intersection [5, 6, 7]. Thus, any point in this intersection stabs D. The problem becomes more interesting if D contains triplets of disks with an empty intersection. It is known that in this case D can be stabbed by four points, due to Danzer (1986) [1] and Stachó (1981) [9]. Danzer's proof uses some ideas from his first unpublished proof in 1956, and Stachó's proof uses similar arguments as in his previous construction of five stabbing points in 1965 [8]. If the disks in D are unit disks, then three points suffice to stab D [3].

As noted in the recent result by Har-Peled et al. [4], Danzer's proof of four stabbing points is fairly involved, and there seems to be no obvious way to turn it into an efficient algorithm. The construction of Stachó is simpler, but not enough for an easy subquadratic algorithm. Har-Peled et al. [4] presented a linear-time algorithm for finding a set of five stabbing points, by solving a corresponding LP-type problem. They left the problem of efficiently finding a set of four stabbing points as an open problem. We present a new proof for stabbing D with four points. Our proof is constructive and gives a linear-time algorithm for finding the points. Even though the algorithm itself is quite simple, its analysis is rather involved.

As for lower bounds, Grünbaum gave an example of 21 pairwise intersecting disks that cannot be stabbed by three points [2]. Danzer reduced the number of disks to ten [1], however, according to [4], this bound is hard to verify. Har-Peled et al. gave a simple construction that uses 13 disks [4]. It would be interesting to find a simple construction for ten disks. Since every set of eight disks can be stabbed by three points [8], it remains open to verify whether or not every set of 9 disks can be stabbed by three points.

2 The Setup and Preliminaries

We denote by $x(p)$ and $y(p)$, the x and y coordinates of a point p in the plane. We denote by $r(d)$, the radius of a disk d in the plane.

Let d^* be the smallest disk (not necessarily in D) that intersects every disk in D. We find a set of four points that stab $D \cup \{d^*\}$. Thus, without loss of generality, we assume that d^* is in D. After a suitable scaling and a suitable translation, we assume that d^* has radius 1 and its center c^* is the origin $(0, 0)$. Let D^- be the set of all disks in D that do not contain c^*. For every disk $d \in D^-$ we define $\delta(d) = |cc^*| - r(d)$, where c is the center of d; see Figure 2 for an illustration. We denote by $D^-_{\leq k}$, the set of all disks in D^- whose radius is at most k.

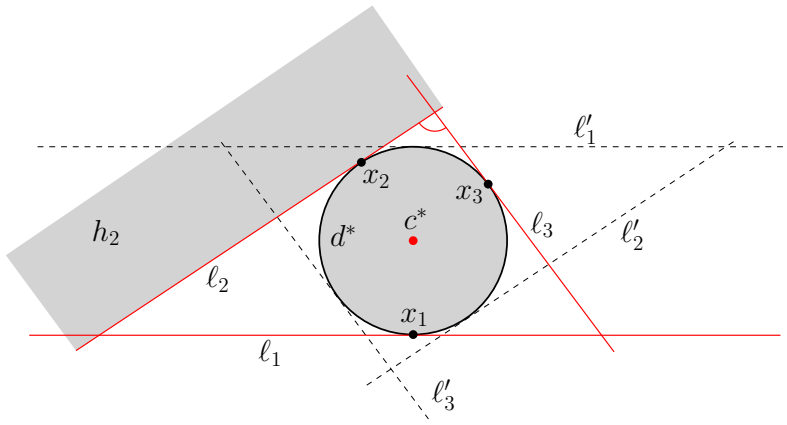

Figure 1 Illustration of the setup and notations.

Our choice of d^*, ensures that it is tangent to three disks, say d_1, d_2, d_3, of D. Let x_1, x_2, x_3 be the points of tangency of d^* with d_1, d_2, d_3, respectively. Our choice of d^* also ensures that c^* is in the triangle $\triangle x_1x_2x_3$. For each $i \in \{1, 2, 3\}$, we denote by ℓ_i the tangent line to d^* at x_i, by ℓ'_i the reflection of ℓ_i with respect to c^*, and by h_i the closed halfplane with boundary line ℓ_i that contains d_i. See Figure 1.

Base setting: Let Δ be the triangle formed by the intersection points of ℓ_1, ℓ_2, and ℓ_3. After a suitable relabeling and rotation we assume that $x_1 = (0, -1)$, the line ℓ_2 has positive

slope, the line ℓ_3 has negative slope, and the largest angle of Δ is at the intersection of ℓ_2 and ℓ_3, as depicted in Figure 1.

In the second setting, we assume without loss of generality that the center of d' is on the positive x-axis, where d' is a disk in $D^-_{\leq k}$ with maximum $\delta(d')$, for some values of k. Later, whenever we use this setting, we specify the appropriate value of k.

3 Stabbing Algorithm

Find the disk d^*, add it to D, and compute the set D^-. Let $d_{\min}$ denote the smallest disk in D^-, and let $r_{\min}$ denote its radius. We show how to compute a set S of four points that stab all disks in D. We consider three cases, depending on the value of $r_{\min}$.

- $r_{\min} \geq 4$: Set $S = \{(0,0), (-4,1), (4,1), (0,-3)\}$, assuming the Base setting.

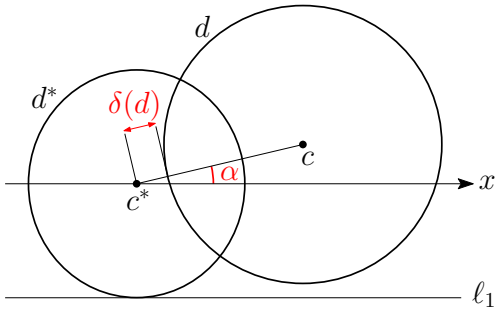

Figure 2 Illustration of $\delta(d)$ and the angle α.

- $r_{\min} \leq 2$: Let $d \in D^-_{\leq 2}$ be the disk with maximum $\delta(d)$, and let c be its center. Assume the Base setting and that c has positive x-coordinate. (If c has negative x-coordinate, then by a suitable reflection and relabeling we can guaranty this.) Let α be the convex angle between the segment $cc*$ and the x-axis; see Figure 2. Depending on α and the y-coordinate of c we consider three sub-cases.
  1. $\alpha \leq 17°$: Set $S = \{(-0.5,0), (0,-1.7), (0,1.7), (1.5,0)\}$.
  2. $\alpha > 17°$ and $y(c) \geq 0$: Set $S = \left\{(-0.5,0), (0.5,-2.5), (-0.5,1.83), \left(\frac{1}{2}+\frac{2\sqrt{6}}{5}, \frac{1}{5}\right)\right\}$.
  3. $\alpha > 17°$ and $y(c) < 0$: Set $S = \left\{(-0.5,0), (0.5,2.5), (-0.5,-1.83), \left(\frac{1}{2}+\frac{2\sqrt{6}}{5}, -\frac{1}{5}\right)\right\}$.
- $2 < r_{\min} < 4$: This case involves four sub-cases. In the first three sub-cases, we assume the second setting, where we pick a disk d'. Again after a suitable rotation we assume that the center of d' is on the positive x-axis. In the last sub-case we assume the Base setting.
  1. If there exists a disk $d \in D^-_{\leq 5}$ with $\delta(d) \geq 0.5$, then let d' be such a disk with maximum $\delta(d')$. Then we set $S = \{(0,0), (2,0), (0.4,2), (0.4,-2)\}$.
  2. Else, if there exists a disk $d \in D^-_{\leq 20}$ with $\delta(d) \geq 0.5$, then let d' be such a disk with maximum $\delta(d')$. Then we set $S = \{(0,0), (2,0), (-0.15,2.7), (-0.15,-2.7)\}$.
  3. Else, if there exists a disk $d \in D^-_{\leq 5}$ with $\delta(d) \geq 0.11$, then let d' be such a disk with maximum $\delta(d')$. Then we set $S = \{(0,0), (2,0), (-0.15,1.75), (-0.15,-1.75)\}$.
  4. Otherwise, set $S = \{(0,0), (2.5,1), (-2.5,1), (0,-1.52)\}$, assuming the Base setting.

This is the end of our algorithm and computation of S. We claim that S stabs D. In Subsection 3.1 we justify our claimed linear running time, and in Section 4 we prove the correctness of the algorithm.

3.1 Running Time Analysis

All transformations, i.e., translations, rotations, and reflections, can be done in $O(|D|)$ time. The smallest disk d^* that intersects all disks in D, can be found in $O(|D|)$ time by using linear programing. The smallest disk $d_{\min}$, that does not contain c^*, and also the disks d and d', with maximum $\delta(d)$ and $\delta(d')$, can be found in $O(|D|)$ time. Given d^*, $d_{\min}$, d, and d', the set S can be found in constant time. Therefore, the total running time of the algorithm is $O(|D|)$.

4 Correctness Proof

In this section we prove the correctness of the algorithm, that is, we prove that the set S computed by the algorithm stabs D. We prove this for the three cases ($r_{\min} \geq 4$, $r_{\min} \leq 2$, and $2 < r_{\min} < 4$) separately in Subsections 4.1, 4.2, and 4.3. Recall the three disks, d_1, d_2, and d_3, that touch d^* at the points of tangency of ℓ_1, ℓ_2, and ℓ_3, respectively. Any disk $d \in D$ that we consider in our proofs should intersect these three disks.

4.1 Proof of Case $r_{\min} \geq 4$

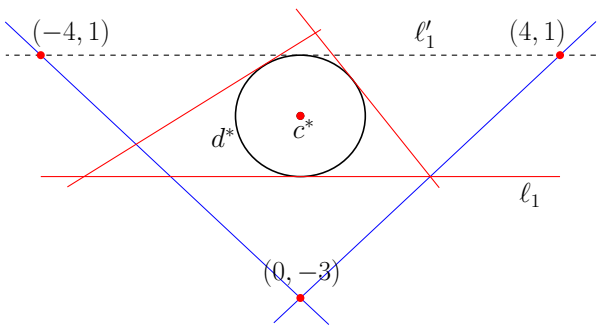

Figure 3 Four stabbing points for the case where $r_{\min} \geq 4$.

Recall that we are in the Base setting, and $S = \{c^* = (0,0), (-4,1), (4,1), (0,-3)\}$ as depicted in Figure 3. We prove that each disk in D contains at least one point of S.

By the definition of D^-, any disk in $D \setminus D^-$ contains $c^* = (0,0)$. Now consider any disk $d \in D^-$ and let c denote its center. Since $r_{\min} \geq 4$, we have $r(d) \geq 4$.

1. If c lies below or on the line through $(4,1)$ and $(0,-3)$, then by Observations 2 and 3, d contains $(4,1)$ or $(0,-3)$. To see this, let l be the line through $a = (4,1)$ and $b = (0,-3)$, and V be the strip defined by the lines perpendicular to l through a and b, respectively. The role of the disk η in these observations is filled by the disk d^*, which is contained in the lower part of V. If c (the center of d) lies outside V, then, by Observation 2, d contains $(4,1)$ or $(0,-3)$.
   Otherwise (c lies inside V), consider the disk f of radius 4 centered at $(4,-3)$ (which is in the upper part of V), and notice that its boundary passes through a and b and is tangent to d^*. Now, by Observation 3, where the role of the disk δ is filled by the disk f, d contains $(4,1)$ or $(0,-3)$, since $r(d) \geq r(f) = 4$.
2. If c lies below or on the line through $(-4,1)$ and $(0,-3)$, then by an argument similar to the previous case, d contains $(-4,1)$ or $(0,-3)$.
3. If c lies on or above the line through $(-4,1)$ and $(4,1)$ (i.e., the line ℓ_1') and $x(c) \notin [-4,4]$, then, by Observation 2, d contains $(-4,1)$ or $(4,1)$, where the role of the disk η is filled by the disk d^*.
4.

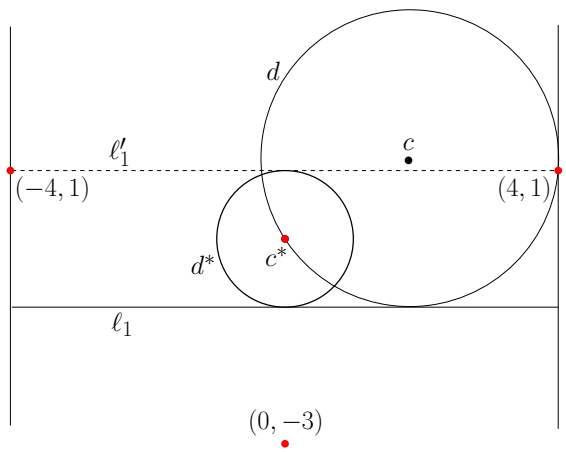

Figure 4 Illustration of the case where c lies above ℓ_1' and $c(x) \in [-4,4]$ (more precisely, $x(c) \in [0.4]$ and $y(c) > 3$).

If c lies on or above ℓ_1' and $x(c) \in [-4,4]$, then we distinguish between two simple cases. If $y(c) \leq 3$, then it is easy to verify that d contains at least one of the points $(-4,1)$ and $(4,1)$ (since c lies in the union of the disks of radius 4 around these points, as $d \in D^-$). If $y(c) > 3$, then, by Observation 4, d contains $(-4,1)$ or $(4,1)$. To see this, assume w.l.o.g. that $x(c) \in [0,4]$, and let $c^* = (0,0)$, $(4,1)$, and ℓ_1 play the roles of a, b, and l in Observation 4, respectively. Then V is the vertical strip whose sides pass through a and b, respectively. Moreover, let d' be the disk with center in V whose boundary passes through c^* and $(4,1)$ and is tangent to ℓ_1 (see Figure 4); it is easy to verify that d''s center lies below the horizontal line $y = 2$. Then, d' and d play the roles of δ and ϵ in Observation 4, and according to the observation d contains c^* or $(4,1)$. But since we are assuming that $c^* \notin d$, we conclude the d contains $(4,1)$.
5. If c is in the triangle with corners $(-4,1)$, $(4,1)$, and $(0,-3)$, then since $r_{\min} \geq 4$ it is stabbed by at least one of the points in S.

4.2 Proof of Case $r_{\min} \leq 2$

Recall the disk d with center c, as the disk with maximum $\delta(d)$ in $D^-_{\leq 2}$. In this case we are in the Base setting and c has positive x-coordinate. Recall α as the convex angle between the segment $cc*$ and the x-axis as in Figure 2. Depending on α and $y(c)$, our algorithm computes $S = \{p^l, q^-, q^+, p^r\}$ as follows:

1. $\alpha \leq 17°$:

$$p^l = (-0.5, 0),\ q^- = (0, -1.7),\ q^+ = (0, 1.7),\ p^r = (1.5, 0).$$

2. $\alpha > 17°$ and $y(c) \geq 0$:

$$p^l = (-0.5, 0),\ q^- = (0.5, -2.5),\ q^+ = (-0.5, 1.83),\ p^r = \left(\frac{1}{2} + \frac{2\sqrt{6}}{5}, \frac{1}{5}\right).$$

3. $\alpha > 17°$ and $y(c) < 0$:

$$p^l = (-0.5, 0),\ q^+ = (0.5, 2.5),\ q^- = (-0.5, -1.83),\ p^r = \left(\frac{1}{2} + \frac{2\sqrt{6}}{5}, -\frac{1}{5}\right).$$

We prove for each of the above cases that S stabs D.

Any disk $e \in D$ intersects the line ℓ_1. To see this, if e is centered at a point in h_1, where h_1 is the half plane defined by ℓ_1 that does not contain c^*, then since e must intersect d^* it intersects ℓ_1. If e is centered at a point not in h_1, then since e must intersect d_1 it intersects ℓ_1. Moreover, if e's center is with positive y-coordinate, then it also intersects ℓ'_1. In Section 4.2.4 we prove the following claim.

▶ Claim 1. Any disk in D that is centered at a point of negative y-coordinate and is not stabbed by q^- nor p^l intersects ℓ'_1.

Therefore, we may restrict our attention only to disks in D that intersect both ℓ_1 and ℓ'_1. Consider the vertical strip V whose left and right boundaries are the vertical lines through p^l and p^r, respectively.

▶ Claim 2. Any disk $e \in D$, with center in V, contains p^l or p^r.

Proof. We distinguish between two cases w.r.t. α and apply Observation 4 in these two cases. In both cases, if the center of e is above the x-axis then ℓ_1 plays the role of ℓ (in Observation 4), otherwise ℓ'_1 plays the role of ℓ.

If $\alpha \leq 17°$, then $x(p^r) = \frac{3}{2}$ and the claim follows from Observation 4 where d^*, e, p^l, and p^r play the roles of δ, ϵ, a, and b, respectively.

If $\alpha > 17°$ then $x(p^r) = \frac{1}{2} + \frac{2\sqrt{6}}{5}$. Let d' be the disk (not necessarily in D) of radius 1 that is centered at $(0.5, 0)$. Observe that the points $\left(\frac{1}{2} + \frac{2\sqrt{6}}{5}, \frac{1}{5}\right)$ and $\left(\frac{1}{2} + \frac{2\sqrt{6}}{5}, -\frac{1}{5}\right)$ lie on the boundary of d'. The claim follows from Observation 4 where d', e, p^l, and p^r play the roles of δ, ϵ, a, and b, respectively. ◀

Let Q_1, Q_2, Q_3, and Q_4 be the four quadrants of the plane in counterclockwise order around c^* such that Q_1 contains all points with positive x- and y-coordinates. We define four disks d^{r+}, d^{l+}, d^{l-}, and d^{r-} as follows (see Figures 5 and 9):

- d^{r+} is the disk, with center in Q_1, with x- and y-coordinates more than 1, that is tangent to ℓ_1, and has p^r and q^+ on its boundary.
- d^{l+} is the disk, with center in Q_2, that is tangent to ℓ_1, and has p^l and q^+ on its boundary.

- d^{l-} is the disk, with center in Q_3, that is tangent to ℓ_1', and has p^l and q^- on its boundary.
- d^{r-} is the disk, with center in Q_4 with x-coordinate more than 1 and with y-coordinate less than -1, that is tangent to ℓ_1', and has p^r and q^+ on its boundary.

In Sections 4.2.1, 4.2.2 and 4.2.3 we prove the following two lemmas.

▶ **Lemma 1.** *Point q^+ lies above the mutual tangent of d^* and d.*

▶ **Lemma 2.** *Disks d^{l+} and d^{l-} do not intersect d; and disks d^{r+} and d^{r-} do not intersect d^*.*

The following lemma together with Claim 2 implies that S stabs D.

▶ **Lemma 3.** *Any disk of D, that has its center outside V, contains a point of $S = \{p^l, p^r, q^+, q^-\}$.*

Proof. We consider four cases with respect to which quadrant (with apex at c^*) the center of e belongs.

Let $e \in D$ be a disk that is centered in the second quadrant and outside V. If q^+ lies above ℓ_1', then we have by Corollary 4 that e contains p^l or q^+. To see that, p^l, q^+, d, e, d^{l+} and ℓ_1, play the role of a, b, η', ϵ, δ and ℓ in Corollary 4. Else, q^+ lies below ℓ_1' and above the mutual tangent of d^* and d as shown in Lemma 1. We have by Observation 6 that e contains p^l or q^+. To see that, p^l, q^+, d, d^{l+}, e d^* and ℓ_1, play the role of a, b, η, δ, ϵ, γ and ℓ in Observation 6.

Let $e \in D$ be a disk that is centered at the third quadrant and outside V. Then, since e intersects ℓ_1' this case is analogous to the previous case.

Let $e \in D$ be a disk that is centered at the first quadrant and outside V. Then, we have by Corollary 4 (reflected with respect to the y-axis) that e contains p^r or q^+. To see that, p^r, q^+, d^*, e, d^{r+} and ℓ_1, play the role of a, b, η', ϵ, δ and ℓ in Corollary 4.

Let $e \in D$ be a disk that is centered at the fourth quadrant and outside V. Then, since e intersects ℓ_1' this case is analogous to the previous case. ◀

In the rest of this section we provide the proofs for the claims that we stated without proof. We distinguish between the three main cases with respect to the location of c (d's center). That is, (i) $\alpha \leq 17°$ in Section 4.2.1; (ii) $\alpha > 17°$ and $y(c) > 0$ in Section 4.2.2; (iii) $\alpha > 17°$ and $y(c) < 0$ in Section 4.2.3.

4.2.1 $\alpha \leq 17°$

Recall that in this case $q^+ = (0, 1.7)$. Let t be the upper mutual tangent of d^* and d. In order to be able to apply Observation 6, we first need to prove the following claim.

▶ Claim 3. q^+ is above t.

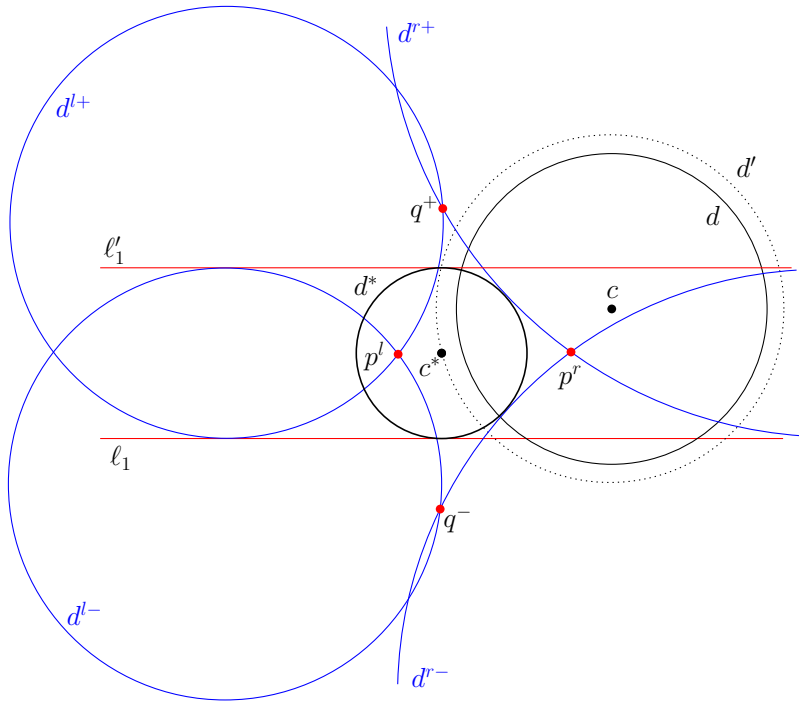

Figure 5 Illustration of d, d^{r+}, d^{l+}, d^{l-}, and d^{r-} when $\alpha \leq 17°$.

Proof. By our assumptions on the underlying setting we know that $x(c) > 0$. Moreover, d intersects d^* but is not stabbed by c^*, and d intersects the line l_1, so $y(c) \leq 1$ (since $r(d) \leq 2$). Let t_{q^+} be the line with positive slope tangent to d^* and passing through q^+; see Figure 6. If d lies below t_{q^+}, then q^+ is clearly above t and we are done. So assume that d intersects t_{q^+}, i.e., the distance between c and t_{q^+} is at most $r(d)$. Since c is below t_{q^+} and $r(d) \leq 2$, we conclude that c lies in the strip U defined by t_{q^+} and the line parallel to t_{q^+} at distance 2 from t_{q^+} and below t_{q^+}. Moreover, c is closer to t_{q^+} than to c^*, so c must lie on the 'right' side of the bisector between c^* and t_{q^+}. Finally, c must also lie in the convex wedge W defined by the rays emanating from c^* of angles 17° and $-17°$, respectively. Our

calculations below show that the intersection of these three regions is empty, leading to the conclusion that d does not intersect t_{q^+}.

Indeed, t_{q^+}'s point of tangency is $(-\frac{3\sqrt{21}}{17}, \frac{10}{17})$ and t_{q^+}'s equation is $y = \frac{6.3}{\sqrt{21}}x + 1.7$. Thus, the equation of the lower boundary of the strip U is $y = \frac{6.3}{\sqrt{21}}x - 1.7$. The bisector between c^* and t_{q^+} is the parabola P:

$$x^2 + y^2 = \frac{21}{6.3^2 + 21}\left(\frac{6.3}{\sqrt{21}}x - y + 1.7\right)^2 .$$

Since $x(c) > 0$ and c must lie in U and on the 'right' side of P, it is enough to show that any point satisfying these conditions does not lie in W. To see this, we calculate the point p and the angle β corresponding to it, where p is the higher intersection point between P and the lower boundary of U; see Figure 6. We get that $p = (\sqrt{3}(\frac{10}{17} + \frac{3\sqrt{7}}{17}), \frac{9\sqrt{7}}{17} - \frac{10}{17})$ and $\beta > 23°$, and therefore any point satisfying these conditions corresponds to an angle greater than β.

◀

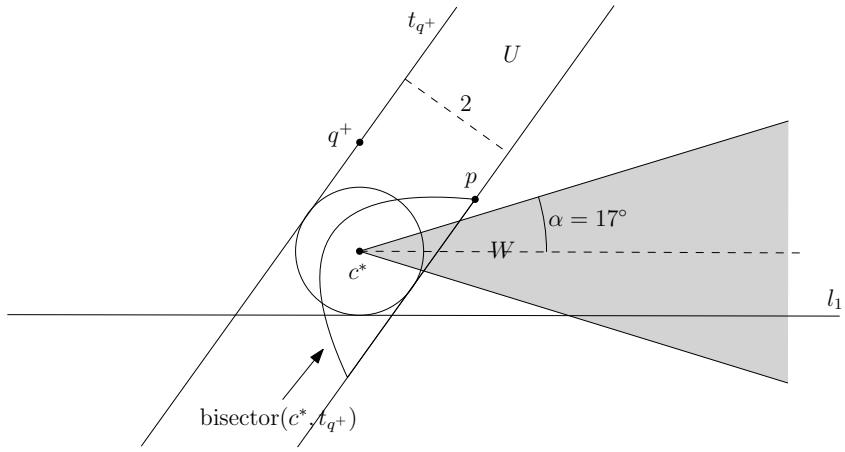

Figure 6 Proof of Claim 3.

First we prove that d^{l+} and d^{l-} do not intersect d. Because of symmetry, we prove this only for d^{l+}. To that end, let (a, b) denote the center of d^{l+}; notice that $a \leq 0$ and $b \geq 0$. Since d^{l+} is tangent to ℓ_1 and has $p^l = (-0.5, 0)$ and $q^+ = (0, 1.7)$ on its boundary, the following equations hold:

1. $r(d^{l+}) = b + 1$,
2. $(a + 0.5)^2 + b^2 = r(d^{l+})^2$,
3. $a^2 + (b - 1.7)^2 = r(d^{l+})^2$.

These equations solve to: $a = \frac{-27}{34} - \frac{3\sqrt{471/5}}{17}, b = \frac{2919}{2890} + \frac{3\sqrt{2355}}{289}$.

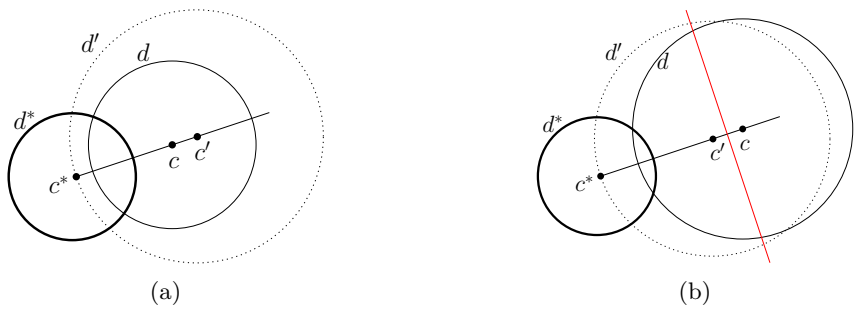

Figure 7 (a) The center c lies on c^*c', and (b) the center c' lies on c^*c.

Let d' be the disk of radius 2 that has c^* on its boundary and has its center $c' = (x', y')$ on the ray from c^* to c, i.e., its center is on a line through the origin that makes angle α with the x-axis; see Figure 7. If fact we have $x' = 2\cos\alpha$ and $y' = 2\sin\alpha$. We claim that if d^{l+} does not intersect d', then it also does not intersect d. To verify this claim we consider two cases: (i) c is on the line segment c^*c' (ii) c' is on the line segment c^*c. In case (i) our claim holds because d' contains d; see Figure 7(a). In case (ii) our claim holds because the center of d^{l+} is closer to c' than to c (the center of d^{l+} and the point c' are on the same side of the the perpendicular bisector of $c'c$) and $r(d') \geq r(d)$; see Figure 7(b).

By the above claim it suffices to show that d^{l+} does not intersect d', that is the distance between their centers is more than the sum of their radii: $(a-x')^2+(b-y')^2 > (2+(b+1))^2$. This can be verified by plugging a, b, x', and y' as follows:

$$(a-x')^2+(b-y')^2 = \ (a-x')^2+(y'-b)^2 =$$
$$\left(2\cos\alpha+\frac{27}{34}+\frac{3\sqrt{471/5}}{17}\right)^2+\left(\frac{2919}{2890}+\frac{3\sqrt{2355}}{289}-2\sin\alpha\right)^2 \geq$$
$$\left(2\cos 17^\circ+\frac{27}{34}+\frac{3\sqrt{471/5}}{17}\right)^2+\left(\frac{2919}{2890}+\frac{3\sqrt{2355}}{289}-2\sin 17^\circ\right)^2 >$$
$$\left(2+\frac{2919}{2890}+\frac{3\sqrt{2355}}{289}+1\right)^2.$$

The above inequalities imply that d^{l+} does not intersect d'. Therefore d^{l+} does not intersect d.

Now we prove that d^{r+} and d^{r-} do not intersect d^*. Because of symmetry, we show this only for d^{r+}. Let (a,b) denote the center of d^{r+}, and recall that $a \geq 1$ and $b \geq 1$. Since d^{r+} is tangent to ℓ_1 and has $p^r = (1.5, 0)$ and $q^+ = (0, 1.7)$ on its boundary, the following equations hold:

1. $r(d^{r+}) = b+1$,
2. $(a-1.5)^2+b^2 = r(d^{r+})^2$,
3. $a^2+(b-1.7)^2 = r(d^{r+})^2$.

These equations solve to: $a = \frac{81}{34}+\frac{3\sqrt{771/5}}{17}, b = \frac{6619}{2890}+\frac{9\sqrt{3855}}{289}$.

To prove that d^{r+} and d^* do not intersect, it suffices to show that the distance between their centers is more than the sum of their radii: $(a-0)^2+(b-0)^2 > (1+(b+1))^2$. This can be verified by plugging a and b as follows:

$$\left(\frac{81}{34}+\frac{3\sqrt{771/5}}{17}\right)^2+\left(\frac{6619}{2890}+\frac{9\sqrt{3855}}{289}\right)^2 > \left(1+\frac{6619}{2890}+\frac{9\sqrt{3855}}{289}+1\right)^2.$$

The above inequality implies that d^{r+} does not intersect d^*.

4.2.2 $\alpha > 17^\circ$ and $y(c) \geq 0$

Recall that in this case $q^+ = (-0.5, 1.83)$. Let t be the upper mutual tangent of d^* and d. In order to be able to apply Observation 6, we first need to prove the following claim.

▶ Claim 4. q^+ is above t.

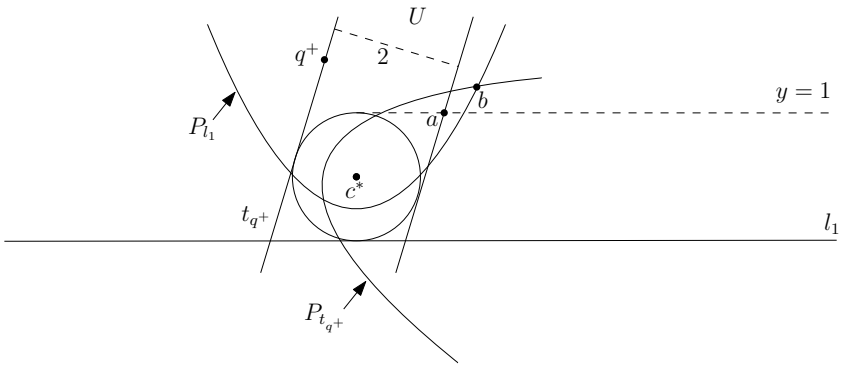

Figure 8 Proof of Claim 4.

Proof. By our assumptions on the underlying setting we know that c is in the first quadrant. Moreover, d intersects d^* but is not stabbed by c^*, and d intersects the line l_1, so $y(c) \leq 1$ (since $r(d) \leq 2$). Let t_{q^+} be the line with positive slope tangent to d^* and passing through q^+; see Figure 8. If d lies below t_{q^+}, then q^+ is clearly above t and we are done. So assume that d intersects t_{q^+}, i.e., the distance between c and t_{q^+} is at most $r(d)$. Since c is below t_{q^+} and $r(d) \leq 2$, we conclude that c lies in the strip U defined by t_{q^+} and the line parallel to t_{q^+} at distance 2 from t_{q^+} and below t_{q^+}. Moreover, $x(c) \leq x(a)$, where a is the intersection point between the lower boundary of U and the line $y = 1$ (since $y(c) \leq 1$). On the other hand, c is closer to t_{q^+} than to c^*, so c must lie on the 'right' side of the bisector $P_{t_{q^+}}$ between c^* and t_{q^+}, and c is closer to l_1 than to c^*, so c must also lie on the 'right' side of

the bisector P_{l_1} between c^* and l_1. But, any point in the first quadrant that is on the 'right' side of both these bisectors has x-coordinate greater than that of b, the right intersection point between $P_{t_{q^+}}$ and P_{l_1}. Our calculations below show that $x(a) < x(b)$, so d cannot intersect t_{q^+}.

Indeed, t_{q^+}'s equation is $y = (\frac{61}{50} + \frac{\sqrt{\frac{8663}{3}}}{25})x + \frac{61}{25} + \frac{\sqrt{\frac{8663}{3}}}{50}$, and therefore the equation of the lower boundary of the strip U is $y = (\frac{61}{50} + \frac{\sqrt{\frac{8663}{3}}}{25})x - (\frac{61}{25} + \frac{\sqrt{\frac{8663}{3}}}{50})$ and $x(a) = \frac{\sqrt{25989}}{83} - \frac{50}{83} < 1.34$. The bisector between c^* and t_{q^+} is the parabola $P_{t_{q^+}}$:

$$x^2 + y^2 = \frac{((\frac{61}{50} + \frac{\sqrt{\frac{8663}{3}}}{25})x - y + (\frac{61}{50} + \frac{\sqrt{\frac{8663}{3}}}{50}))^2}{(\frac{61}{50} + \frac{\sqrt{\frac{8663}{3}}}{25})^2 + 1} ,$$

and the bisector between c^* and l_1 is the parabola P_{l_1}: $x^2 - 2y - 1 = 0$. Finally,

$$x(b) = \frac{1}{283}\left(50 + \sqrt{25989} + \sqrt{2(54289 + 50\sqrt{25989})}\right) > 1.99 ,$$

so clearly $x(a) < x(b)$.

◀

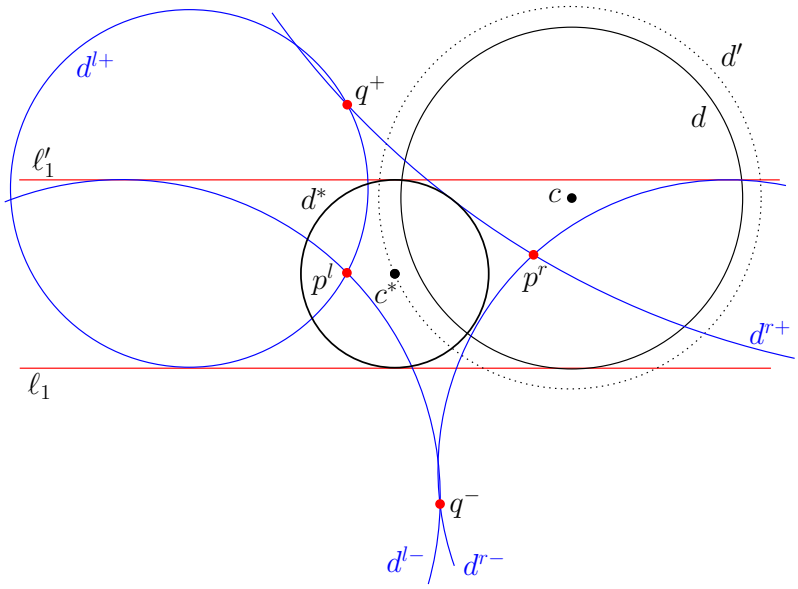

Figure 9 Illustration of d, d^{r+}, d^{l+}, d^{l-}, and d^{r-} when $\alpha > 17°$ and $y(c) \geq 0$.

First we prove that d^{l+} does not intersect d. Let (a, b) denote the center of d^{l+}; notice that $a \leq 0$ and $b \geq 0$. Since d^{l+} is tangent to ℓ_1 and has $p^l = (-0.5, 0)$ and $q^+ = (-0.5, 1.83)$ on its boundary, the following equations hold:

1. $r(d^{l+}) = b + 1$,
2. $(a + 0.5)^2 + b^2 = r(d^{l+})^2$,
3. $(a + 0.5)^2 + (b - 1.83)^2 = r(d^{l+})^2$.

These equations solve to: $a = -\frac{1}{2} - \frac{\sqrt{283}}{10}, b = \frac{183}{200}$.

Let d' be the disk of radius 2 that has c^* on its boundary and has its center c' on the ray from c^* to c, i.e., its center is on a line through the origin of angle α with the x-axis. We claim that if d^{l+} does not intersect d', then it also does not intersect d. To verify this claim we consider two cases: (i) c is on the line segment c^*c' (ii) c' is on the line segment c^*c. In case (i) our claim holds because d' contains d. In case (ii) observe that c is located below the parabola $x^2 - 2y = 1$ (because otherwise c is closer to c^* than to ℓ_1). This also implies that the angle α is less than $30°$ (because $y(c) \leq 1$). Therefore, the center of d^{l+} is closer to c' than to c, and since the $r(d') \geq r(d)$ our claim holds.

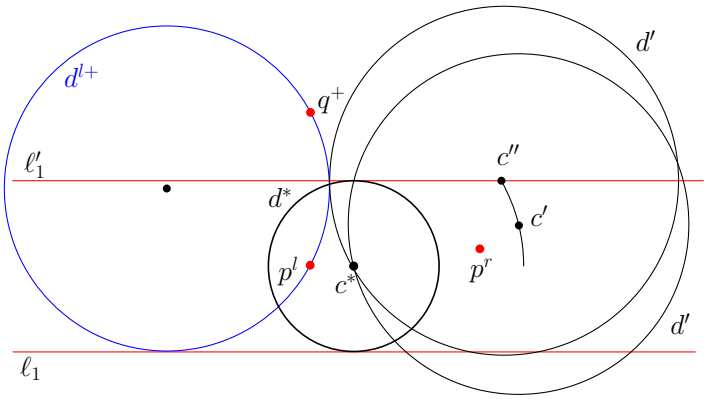

Figure 10 Illustration of d', d'' and d^{l+}, when $\alpha \geq 17°$.

Let d'' be the disk of radius 2 that has c^* on its boundary and has its center $c'' = (\sqrt{3}, 1)$, i.e., its center is on a line through origin that makes angle 30° with the x-axis. We claim that if d^{l+} does not intersect d'', then it also does not intersect d'. See Figure 10 for illustration. To verify this claim we notice that the center of d^{l+} is closer to c'' than to c' (the bisector between c'' and c' goes through c^* and thus the center of d^{l+} is closer to c''), and thus our claim holds.

By the above claims, it suffices to show that d^{l+} does not intersect d'', that is, the distance between their centers more than the sum of their radii: $(a - \sqrt{3})^2 + (b-1)^2 > (2 + (b+1))^2$. By plugging a and b we get:

$$\left(-\frac{1}{2} - \frac{\sqrt{283}}{10} - \sqrt{3}\right)^2 + \left(\frac{183}{200} - 1\right)^2 > \left(2 + \frac{183}{200} + 1\right)^2.$$

Therefore, d^{l+} does not intersect d''.

Now we prove that d^{l-} does not intersect d. Let (a, b) denote the center of d^{l-}; notice that $a \leq 0$ and $b \leq 0$. Since d^{l-} is tangent to ℓ_1' and has $p^l = (-0.5, 0)$ and $q^- = (0.5, -2.5)$ on its boundary, the following equations hold:

1. $r(d^{l-}) = |b - 1|$,
2. $(a + 0.5)^2 + b^2 = r(d^{l-})^2$,
3. $(a - 0.5)^2 + (b + 2.5)^2 = r(d^{l-})^2$.

These equations solve to: $a = -\frac{9}{10} - \frac{\sqrt{203/2}}{5}, b = -\frac{161}{100} - \frac{\sqrt{406}}{25}$.

Let d'' be a disk of radius 2 that has c^* on its boundary and its center $c'' = (2, 0)$. First we show that if d^{l-} does not intersect d'' it does not intersect d. let d' be a disk of radius 2 tangent to c^* whose center is on the ray from c^* through c. Notice that if d^{l-} intersects d it must intersect d'. To see this consider the two cases with respect to the location of c. If c is between c^* and c' (i.e., $c \in \overline{c^*c}$), then $d \subseteq d'$. Else ($c \notin \overline{c^*c}$) since $r(c) \leq r(c') = 2$, $y(c) \leq 1$ and (a, b) (the center of d^{l-}) is closer to c' than to c, we have that if d^{l-} intersects d it must intersect d'. Now consider the bisector $bis(c', c'')$ between c' and c'' and observe that $bis(c', c'')$ goes through c^* and above (a, b). The latter follows from the fact the angle between $bis(c', c'')$ and the x-axis is at most $15°$ (since the ray from c^* to c is of angle at most $30°$).

Now we show that d^{l-} does not intersect d'', that is the distance between their centers is more than the sum of their radii: $(a - 2)^2 + (b - 0)^2 > (2 + (|b - 1|))^2$.

$$\left(-\frac{9}{10} - \frac{\sqrt{203/2}}{5} - 2\right)^2 + \left(-\frac{161}{100} - \frac{\sqrt{406}}{25}\right)^2 > \left(2 + \frac{161}{100} + \frac{\sqrt{406}}{25} + 1\right)^2.$$

Therefore, d^{l-} does not intersect d''.

Now we prove that d^{r+} does not intersect d^*. Let (a, b) denote the center of d^{r+}; notice that $a > 1$ and $b > 1$. Since d^{r+} is tangent to ℓ_1 and has $p^r = (1/2 + 2\sqrt{6}/5, 1/5)$ and $q^+ = (-0.5, 1.83)$ on its boundary, the following equations hold:

1. $r(d^{r+}) = b + 1$,
2. $(a - (1/2 + 2\sqrt{6}/5))^2 + (b - 1/5)^2 = r(d^{r+})^2$,
3. $(a + 0.5)^2 + (b - 1.83)^2 = r(d^{r+})^2$.

These equations solve to:

$$a = \frac{10075 + 5660\sqrt{6} + \sqrt{8490\left(46169 + 8000\sqrt{6}\right)}}{8150} > 5.836 \qquad (a \approx 5.83662)$$

$$b = \frac{13292307 + 3224000\sqrt{6} + 960\sqrt{1415\left(46169 + 8000\sqrt{6}\right)} + 400\sqrt{8490\left(46169 + 8000\sqrt{6}\right)}}{5313800}$$

$$< 7.51 \qquad (b \approx 7.50912)$$

Now we show that d^{r+} does not intersect d^*, that is the distance between their centers is more than the sum of their radii.

$$(a - 0)^2 + (b - 0)^2 > (1 + (b + 1))^2$$

$$a^2 - 4 - 4b > 0$$

$$5.836^2 - 4 - 4 * 7.51 > 0$$

Consider disk d^{r-}, and let (a, b) be its center (recall that $a > 1$ and $b < -1$). Since d^{r-} is tangent to ℓ_1' and has $p^r = (1/2 + 2\sqrt{6}/5, 1/5)$ and $q^- = (0.5, -2.5)$ on its boundary, the following equations hold:

1. $r(d^{r-}) = |b - 1|$,
2. $(a - \frac{1}{2} - \frac{2\sqrt{6}}{5})^2 + (b - 1/5)^2 = r(d^{r-})^2$,
3. $(a - 0.5)^2 + (b + 2.5)^2 = r(d^{r-})^2$.

Solving these equations we get that

$$a = \frac{1}{54}(27 + 28\sqrt{6} + 2\sqrt{2310}) > 3.52, \qquad b = \frac{-1393}{972} - \frac{8\sqrt{385}}{243} > -2.08.$$

Now we show that d^{r-} does not intersect d^*, that is the distance between their centers is more than the sum of their radii.

$$(a - 0)^2 + (b - 0)^2 > (1 - (b - 1))^2$$
$$a^2 - 4 + 4b > 0$$
$$3.52^2 - 4 + 4 * (-2.08) > 0$$

4.2.3 $\alpha > 17°$ and $y(c) < 0$

This case is identical under reflection with respect to the x-axis to Section 4.2.2.

4.2.4

In this section, we show that any disk $e \in D$ that is centered at a point of negative y-coordinate and does not contain p^l nor q^- intersects ℓ_1'. Assume towards contradiction that there exists such a disk e that does not intersect ℓ_1'. We first consider the case where the center of e ($c(e)$) is below q^- (w.r.t. the y-coordinate). Then, we consider the case where the center of e lies above q^- (and has negative y-coordinate). In both cases we show that e cannot exist.

▶ Claim 5. Let $e \in D$ be a disk whose center is below q^- and does not contain p^l nor q^-, then e intersects ℓ_1'.

Proof. We distinguish between two cases according to the x-coordinate of e's center. If $c(e)$ has negative x-coordinate, then let t be the vertical line through the point $(1, 0)$. In this case it is sufficient to show that the disk e' (whose center has negative x-coordinate and y-coordinate below q^-) that is tangent to t and d^* and has the point q^- on its boundary intersects ℓ_1', since this implies that e intersects ℓ_1'.

If $c(e)$ has positive x-coordinate, then we consider two sub-cases according to the location of d's center. If $c(d)$ has positive y-coordinate, then let t be the vertical line through point $(-1, 0)$; otherwise, let t be the line tangent to d^* at a point above the x-axis and forming an angle of $30°$ with the (positive) x-axis. Notice that in the latter sub-case ($c(d)$ has negative y-coordinate), the angle between ℓ_2 and the (positive) x-axis is at most $30°$, since otherwise d does not intersect ℓ_2 (as its radius is at most 2). In both sub-cases it is sufficient to show that the disk e' (whose center has positive x-coordinate and y-coordinate below q^-) that is tangent to t and d^* and has the point q^- on its boundary intersects ℓ_1', since this implies that e intersects ℓ_1'.

Let e' be a disk whose center is below q^- that is tangent to t and d^* and has the point q^- on its boundary, and let (a, b) be its center.

First consider the case where $c(e)$ has negative x-coordinate. We have the following equations:

1. $r(e') = |1 - a|$,
2. $a^2 + b^2 = (r(e') + 1)^2$, and
3. $(a - x(q^-))^2 + (b - y(q^-))^2 = r(e')^2$.

Solving these equations when $q^- = (0, -17/10)$ we get that $b > -5.4$ and $r(e') > 7$. Solving these equations when $q^- = (1/2, -5/2)$ we get that $b > -4.9$ and $r(e') > 5.9$. Solving these equations when $q^- = (-1/2, -183/100)$ we get that $b > -13$ and $r(e') > 40$. Thus, in all three cases e' intersects ℓ_1' $(b + r \geq 1)$.

Next, consider the sub-case where $c(e)$ has positive x-coordinate and d has positive y-coordinate. We have the following equations:

1. $r(e') = |1 + a|$,
2. $a^2 + b^2 = (r(e') + 1)^2$, and
3. $(a - x(q^-))^2 + (b - y(q^-))^2 = r(e')^2$.

Solving these equations when $q^- = (0, -17/10)$ we get that $b > -5.4$ and $r(e') > 7$. Solving these equations when $q^- = (1/2, -5/2)$ we get that $b > -20$ and $r(e') > 80$. Thus, in all three cases e' intersects ℓ_1' $(b + r \geq 1)$.

Finally, consider the sub-case where $c(e)$ has positive x-coordinate and $c(d)$ has negative y-coordinate. We have the following equations:

1. $r(e') = \frac{|\sqrt{3}b - a - 2|}{2}$,
2. $a^2 + b^2 = (r(e') + 1)^2$, and
3. $(a - x(q^-))^2 + (b - y(q^-))^2 = r(e')^2$.

Solving these equations when $q^- = (0, -17/10)$ we get that $b > -17$ and $r(e') > 25$. Solving these equations when $q^- = (-1/2, -183/100)$ we get that $b > -64$ and $r(e') > 80$. Thus, in all three cases e' intersects ℓ_1' $(b + r \geq 1)$.

◀

In the rest of this section we assume that the center of e has negative y-coordinate and lies above q^-. Recall that we are in the *base setting* and the angle between ℓ_2 and ℓ_3 is the largest in the triangle Δ (formed by ℓ_1, ℓ_2, and ℓ_3). Let β be the angle of Δ between ℓ_1 and ℓ_3, and let γ be the angle of Δ between ℓ_1 and ℓ_2. We distinguish between three cases according to the angle β. In each of these cases we show that e does intersect both ℓ_2 and ℓ_3, and therefore cannot exist (in D).

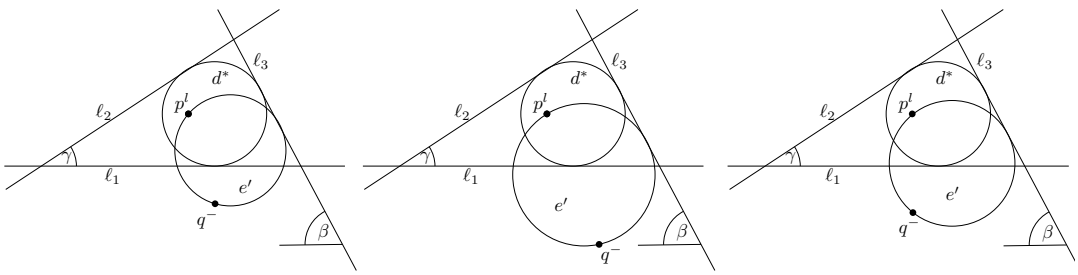

Figure 11 Left: $q^- = (0, -1.7)$. Middle: $q^- = (0.5, -2.5)$. Right: $q^- = (-0.5, -1.83)$.

Let e' be the disk, with center of negative y-coordinate and above q^-, tangent to p^l, q^- and ℓ_3, where the point of tangency with ℓ_3 is below ℓ_1' (otherwise, e' clearly intersects ℓ_1'). We observe that it is sufficient to show that e' does not intersect both ℓ_2 and ℓ_3, since this implies that any other disk whose center is of negative y-coordinate and above q^- that avoids p^l and q^- and intersects ℓ_3 below ℓ_1' does not intersect ℓ_2; see Figure 11.

▶ Claim 6. If the angle $\beta \leq 45°$, then e' does not intersect ℓ_2.

Proof. Let t be the vertical line through the point $(-1, 0)$. Observe that it is sufficient to show that e' does not intersect t, since this implies that e' does not intersect ℓ_2. It is enough to show that e' does not intersect t when $\beta = 45°$. Notice that if $\beta = 45°$, then the equation of ℓ_2 is $y = -x + \sqrt{2}$. Let $c(e') = (a, b)$.

Since e' is tangent to ℓ_3 and has p^l and q^- on its boundary, the following equations hold:

1. $(a - x(p^l))^2 + (b - y(p^l))^2 = r(e)^2$,
2. $(a - x(q^-))^2 + (b - y(q^-))^2 = r(e)^2$, and
3. $\frac{(a+b-\sqrt{2})^2}{2} = r(e)^2$.

Solving these equations when $p^l = (-1/2, 0)$ and $q^- = (0, -17/10)$ we get that $a > 0.44$ and $r(e') < 1.15$. Solving these equations when $p^l = (-1/2, 0)$ and $q^- = (1/2, -5/2)$ we get that $a > 0.45$ and $r(e') < 1.44$. Solving these equations when $p^l = (-1/2, 0)$ and $q^- = (-1/2, -183/100)$ we get that $a > 0.45$ and $r(e') < 1.4$. Thus, in all cases e' does intersect t, and therefore does not intersect ℓ_2. ◀

▶ Claim 7. If the angle $45° < \beta \leq 75°$, then e' does not intersect ℓ_2.

Proof. Let t be a line of positive slope that is tangent to d^* at a point above the x-axis and forms an angle of $67.5°$ with the x-axis; the equation of t is $y = \tan(67.5°)x + \frac{1}{\cos(67.5°)}$. Notice that γ, the angle between ℓ_2 and the x-axis, is less than $67.5°$ (since $\beta > 45°$ and the largest angle in Δ is between ℓ_2 and ℓ_3). Observe that it is sufficient to show that e' does not intersect t, since this implies that e' does not intersect ℓ_2. It is enough to show that e' does not intersect t when $\beta = 75°$, and in this case the equation of ℓ_3 is $y = -(2+\sqrt{3})x+\sqrt{2}+\sqrt{6}$.

Let $c(e') = (a, b)$. To show that e' does not intersect t we need to show that the distance of the center of e' from t is more than $r(e')$, that is:

$$(*) \qquad |-a\sin(67.5°) + b\cos(67.5°) - 1| > r(e')\,.$$

Since e' is tangent to ℓ_3 and has p^l and q^- on its boundary, the following equations hold:

1. $(a - x(p^l))^2 + (b - y(p^l))^2 = r(e')^2$,
2. $(a - x(q^-))^2 + (b - y(q^-))^2 = r(e')^2$, and
3. $\frac{|(2+\sqrt{3})a+b-(\sqrt{2}+\sqrt{6})|}{\sqrt{(2+\sqrt{3})^2+1}} = r(e')$.

Solving these equations when $p^l = (-1/2, 0)$ and $q^- = (0, -17/10)$ we get that $a > 0.19$, $b < -0.71$ and $r(e') < 1$. Solving these equations when $p^l = (-1/2, 0)$ and $q^- = (1/2, -5/2)$ we get that $a < -0.02$, $b > 1.26$ and $r(e') < 1.346$. Solving these equations when $p^l = (-1/2, 0)$ and $q^- = (-1/2, -183/100)$ we get that $a < 0.131$, $b > -0.92$ and $r(e') < 1.111$.

Thus, by setting these values in equation $(*)$ we get that in all cases e' does not intersect t, and therefore does not intersect ℓ_2.

◀

▶ Claim 8. If the angle $75° < \beta < 90°$, then e' does not intersect ℓ_2.

Proof. Let t be a line of positive slope that is tangent to d^* at a point above the x-axis and forms an angle of $30°$ with the x-axis; the equation of t is $y = \frac{1}{\sqrt{3}}x + \frac{2}{\sqrt{3}}$. Notice that γ, the angle between ℓ_2 and the x-axis, is less than $30°$ (since $\beta > 75°$ and the largest angle in Δ is between ℓ_2 and ℓ_3). Observe that it is sufficient to show that e' does not intersect t, since this implies that e' does not intersect ℓ_2. It is enough to show that e' does not intersect t when $\beta = 90°$, and in this case the equation of ℓ_3 is $x = 1$.

Let $c(e') = (a, b)$. To show that e' does not intersect t we need to show that the distance of the center of e' to t is more than $r(e')$, that is:

$$(*) \qquad \frac{|\sqrt{3}b - a - 2|}{2} > r(e')\,.$$

Since e' is tangent to ℓ_3 and has p^l and q^- on its boundary, the following equations hold:

1. $(a - x(p^l))^2 + (b - y(p^l))^2 = r(e')^2$,
2. $(a - x(q^-))^2 + (b - y(q^-))^2 = r(e')^2$, and
3. $|a - 1| = r(e')$.

Solving these equations when $p^l = (-1/2, 0)$ and $q^- = (0, -17/10)$ we get that $a = \frac{17\sqrt{471}}{25} - \frac{147}{10}$, $b = \frac{\sqrt{471}}{5} - \frac{51}{10}$ and $r(e') = \frac{157}{10} - \frac{17\sqrt{471}}{25}$. Solving these equations when $p^l = (-1/2, 0)$ and $q^- = (1/2, -5/2)$ we get that $a < -0.42$, $b > -1.42$ and $r(e') < 1.42$. Solving these equations when $p^l = (-1/2, 0)$ and $q^- = (-1/2, -183/100)$ we get that $a = \frac{-1163}{40000}$, $b = \frac{-183}{200}$ and $r(e') = \frac{-1163}{40000}$.

Thus, by setting these values in equation $(*)$ we get that in all cases e' does not intersect t, and therefore does not intersect ℓ_2.

◀

4.3 Proof of Case $2 < r_{\min} < 4$

Recall the disk $d_{\min} \in D^-$ of radius $r_{\min}$. Since $r_{\min} > 2$, any disk in D^- has radius larger than 2, and since $r_{\min} < 4$, $d_{\min} \in D^-_{\leq k}$, for any $k \geq 4$. In each of the following three claims, we pick a disk d' from a set $D^-_{\leq k}$, for some $k \geq 4$. In these claims we **do not** assume the *base setting*; rather we assume, after a suitable rotation, that the center of d' lies on the positive x-axis. In this section we slightly abuse the notation and for a disk e we denote by $x(e)$ and $y(e)$ the x-coordiante and y-coordinate of the center of e, respectively.

▶ Claim 9. Let d' be the disk in $D^-_{\leq 5}$ with maximum $\delta(d')$, and assume that its center lies on the positive x-axis. If $\delta(d') \geq 0.5$, then $\{(0, 0), (2, 0), (0.4, 2), (0.4, -2)\}$ stabs D.

Proof. Any disk in $D \setminus D^-$ contains $(0, 0)$. Thus, we prove the claim for D^-. We claim for any disk $e \in D^-$ that if $y(e) \geq 0$ then e contains $(2, 0)$ or $(0.4, 2)$, otherwise e contains $(2, 0)$ or $(0.4, -2)$. We prove our claim for $y(e) \geq 0$, since the proof for $y(e) < 0$ is symmetric. Notice that the center of d' is $(r(d') + \delta(d'), 0)$. Depending on the sign of $x(e)$ we consider two cases.

$x(e) \leq 0$.

Let d_2 be the disk of radius 2, with negative $x(d_2)$, that has $(0, 0)$ and $(0.4, 2)$ on its boundary. If (x_2, y_2) denotes the center of d_2, then we have the following equations

$$x_2^2 + y_2^2 = 4, \qquad (x_2 - 0.4)^2 + (y_2 - 2)^2 = 4,$$

which solve to $x_2 = \frac{1}{5} - \sqrt{37/13}$ and $y_2 = 1 + \frac{\sqrt{37/13}}{5}$.

Since $r(d') \leq 5$ and $0.5 \leq \delta(d') \leq 1$, it is easy to verify that the distance between the centers of d_2 and d' is greater than the sum of their radii, that is

$$(x_2 - (r(d') + \delta(d')))^2 + (y_2 - 0)^2 > (2 + r(d'))^2.$$

Therefore, d_2 does not intersect d'. We use this fact to show below that any disk $e \in D^-$ with $y(e) \geq 0$ and $x(e) \leq 0$ (that intersects both d' and d^*) must contain the point $q = (0.4, 2)$.

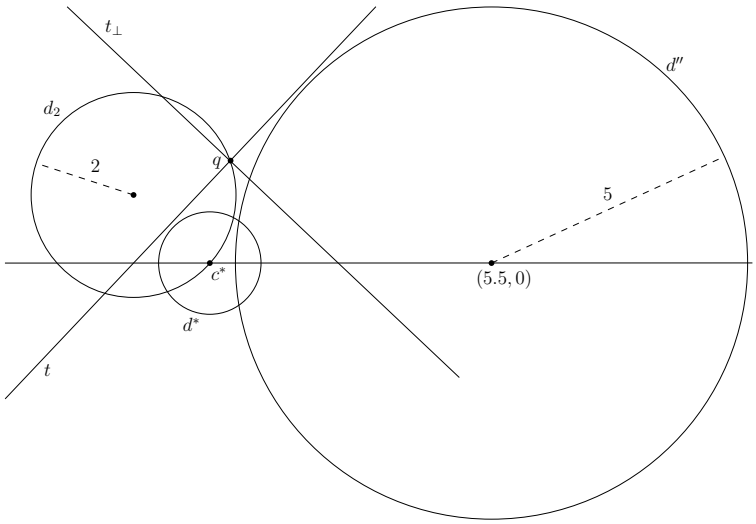

Figure 12 Proof of Claim 9, $c(e)$ in the second quadrant.

Let d'' be the disk of radius 5 centered at $(5.5, 0)$ (see Figure 12). Notice that since e intersects d' it must also intersect d''. Let t' be the (relevant) mutual tangent to d'' and d^*, i.e., $t' : y = \frac{8}{\sqrt{57}}x + \frac{11}{\sqrt{57}}$. It is easy to verify that the point q lies above t'. Now, let t be the line parallel to t' that passes through q, let $t_\perp$ be the line perpendicular to t that passes through q, and let $P = P(q, d^*)$ be the bisector between q and d^*.

We first observe that in the halfplane to the left of the y-axis, $t_\perp$ is above P. This can be verified by showing that for any point p on $t_\perp$ with $x(p) \leq 0$, we have that the distance between p and q is less than the distance between p and d^* (which is the distance between p and c^* minus 1).

If $c(e)$ is above $t_\perp$ then clearly e contains q (since e intersects d^*), so assume that $c(e)$ is below $t_\perp$. Our assumptions on e ($e \in D^-$, $r(e) > 2$, $c(e)$ is in the second quadrant) imply that $c(e)$ is above t. Now, if e intersects t at a point above q, then by the triangle inequality e contains q. Otherwise, since e intersects d'', e must intersect the clockwise arc of d_2 from c^* to q. But, then e contains q (since $r(e) > r(d_2) = 2$ and $c^* \notin e$).

$x(e) > 0$.

Let d_2 be the disk of radius 2, with $x(d_2) > 0.4$, that has $(2, 0)$ and $(0.4, 2)$ on its boundary. If (x_2, y_2) denotes the center of d_2, then we have the following equations

$$(x_2 - 2)^2 + y_2^2 = 4, \qquad (x_2 - 0.4)^2 + (y_2 - 2)^2 = 4,$$

which solve to $x_2 = \frac{6}{5} + \sqrt{59/41}$ and $y_2 = 1 + \frac{4\sqrt{59/41}}{5}$.

The distance between the centers of d_2 and d^* is greater than the sum of their radii, that is $(x_2)^2 + (y_2)^2 > (2 + 1)^2$, which implies that d_2 does not intersect d^*. This, together with

some of our geometric observations, implies that e contains point $(2,0)$ or point $(0.4,2)$. To see this, let l be the line through the points $(2,0)$ and $(0.4,2)$. Let V be the strip that is defined by the two lines perpendicular to l through $(2,0)$ and $(0.4,2)$, respectively. Notice that d^* is contained in V below l. If $c(e)$ is outside V and above l, then by Observation 2 we have that e contains $(2,0)$ or $(0.4,2)$. If $c(e)$ is in V and above l, then by Observation 3 we have that e contains $(2,0)$ or $(0.4,2)$. Finally, if $c(e)$ is below l (recall that $c(e)$ is in the first quadrant), then, since $r(e) > 2$ and $c^* \notin e$, e contains $(0.4,2)$.

◀

▶ Claim 10. Assume that $D^-_{\leq 5}$ does not contain any disk with $\delta(\cdot)$ greater or equal to 0.5. Let d' be the disk in $D^-_{\leq 20}$ with maximum $\delta(d')$, and assume that its center lies on the positive x-axis. If $\delta(d') \geq 0.5$, then $\{(0,0),(2,0),(-0.15,2.7),(-0.15,-2.7)\}$ stabs D.

Proof. Any disk in $D \setminus D^-$ contains $(0,0)$. Thus, we prove the claim for D^-. We claim for any disk $e \in D^-$ that if $y(e) \geq 0$ then e contains $(2,0)$ or $(-0.15,2.7)$, otherwise e contains $(2,0)$ or $(-0.15,-2.7)$. We prove our claim for $y(e) \geq 0$, since the proof for $y(e) < 0$ is symmetric. Notice that the center of d' is $(r(d') + \delta(d'), 0)$. We consider the following three cases.

$x(e) \leq 0$.

Let d_2 be the disk of radius 2, with negative $x(d_2)$, that has $(0,0)$ and $(-0.15,2.7)$ on its boundary. If (x_2,y_2) denotes the center of d_2, then we have the following equations

$$x_2^2 + y_2^2 = 4, \qquad (x_2+0.15)^2 + (y_2-2.7)^2 = 4,$$

which solve to $x_2 = -\frac{3}{40} - \frac{9\sqrt{139/13}}{20}$ and $y_2 = \frac{27}{20} + \frac{\sqrt{139/13}}{40}$.

Since $r(d') \leq 20$ and $0.5 \leq \delta(d') \leq 0.5$, it is easy to verify that the distance between the centers of d_2 and d' is greater than the sum of their radii, that is $(x_2-(r(d')+\delta(d')))^2+y_2^2 > (2+r(d'))^2$.

Therefore, d_2 does not intersect d'. As above, we use this fact to show that any disk $e \in D^-$ with $y(e) \geq 0$ and $x(e) \leq 0$ (that intersects both d' and d^*) must contain the point $q = (-0.15, 2.7)$.

Let d'' be the disk of radius 20 centered at $(20.5,0)$. Notice that since e intersects d' it must also intersect d''. Let t' be the (relevant) mutual tangent to d'' and d^*, i.e., $t' : y = \frac{38}{\sqrt{237}}x + \frac{41}{\sqrt{237}}$. It is easy to verify that the point q lies above t'. Now, let t be the line parallel to t' that passes through q, let $t_\perp$ be the line perpendicular to t that passes through q, and let $P = P(q, d^*)$ be the bisector between q and d^*.

We first observe that in the halfplane to the left of the y-axis, $t_\perp$ is above P. This can be verified by showing that for any point p on $t_\perp$ with $x(p) \leq 0$, we have that the distance between p and q is less than the distance between p and d^* (which is the distance between p and c^* minus 1).

If $c(e)$ is above $t_\perp$ then clearly e contains q (since e intersects d^*), so assume that $c(e)$ is below $t_\perp$. Our assumptions on e ($e \in D^-$, $r(e) > 2$, $c(e)$ is in the second quadrant) imply that $c(e)$ is above t. Now, if e intersects t at a point above q, then by the triangle inequality e contains q. Otherwise, since e intersects d'', e must intersect the clockwise arc of d_2 from c^* to q. But, then e contains q (since $r(e) > r(d_2) = 2$ and $c^* \notin e$).

$x(e) > 0$ **and** $r(e) \geq 5$**.**

Let d_5 be the disk of radius 5, with positive $x(d_5)$, that has $(2,0)$ and $(-0.15, 2.7)$ on its boundary. If (x_5, y_5) denotes the center of d_5, then we have

$$(x_5 - 2)^2 + y_5^2 = 25, \qquad (x_5 + 0.15)^2 + (y_5 - 2.7)^2 = 25,$$

which solve to $x_5 = \frac{37}{40} + \frac{243\sqrt{87/953}}{20}$ and $y_5 = \frac{27}{20} + \frac{387\sqrt{87/953}}{40}$.

Since the distance between the centers of d_5 and d^* is greater than the sum of their radii, i.e., $(x_5)^2 + (y_5)^2 > (1+5)^2$, these disks do not intersect. Thus, using observations 2 and 3 as above, we have that e contains point $(2,0)$ or point $(-0.15, 2.7)$.

$x(e) > 0$ **and** $r(e) < 5$**.**

Recall that $r(e) > 2$. Since $e \in D^-_{\leq 5}$, by the claim's assumption we have that $\delta(e) < 0.5$. Using an idea similar to the one used in the previous case, we show that e contains $(2,0)$ or $(-0.15, 2.7)$. Let d_2 be the disk of radius 2, with positive $x(d_2)$, that has $(2,0)$ and $(-0.15, 2.7)$ on its boundary. If (x_2, y_2) denotes the center of d_2, then

$$(x_2 - 2)^2 + y_2^2 = 4, \qquad (x_2 + 0.15)^2 + (y_2 - 2.7)^2 = 4,$$

which solve to $x_2 = \frac{37}{40} + \frac{27\sqrt{327/953}}{20}$ and $y_2 = \frac{27}{20} + \frac{43\sqrt{327/953}}{40}$.

We claim that d_2 does not intersect the disk of radius 0.5 and center c^*, which we denote by $d_{0.5}$. This claim can be verified by showing that the distance between the centers of these disks is greater than the sum of their radii, that is, $x_2^2 + y_2^2 > (0.5+2)^2$. Thus, again, using observations 2 and 3 we have that e contains point $(2,0)$ or point $(-0.15, 2.7)$. ◀

▶ Claim 11. Assume that $D^-_{\leq 20}$ does not contain any disk with $\delta(\cdot)$ greater or equal to 0.5. Let d' be the disk in $D^-_{\leq 5}$ with maximum $\delta(d')$, and assume that its center lies on the positive x-axis. If $0.11 \leq \delta(d') < 0.5$, then $\{(0,0), (2,0), (-0.15, 1.75), (-0.15, -1.75)\}$ stabs D.

Proof. Any disk in $D \setminus D^-$ contains $(0,0)$. Thus, we prove the claim for D^-. We claim for any disk $e \in D^-$ that if $y(e) \geq 0$ then e contains $(2,0)$ or $(-0.15, 1.75)$, otherwise e contains $(2,0)$ or $(-0.15, -1.75)$. We prove our claim for $y(e) \geq 0$, since the proof for $y(e) < 0$ is symmetric. Notice that the center of d' is $(r(d') + \delta(d'), 0)$. We consider the following three cases.

$x(e) \leq 0$**.**

Let d_2 be the disk of radius 2, with negative $x(d_2)$, that has $(0,0)$ and $(-0.15, 1.75)$ on its boundary. If (x_2, y_2) denotes the center of d_2, then we have the following equations

$$x_2^2 + y_2^2 = 4, \qquad (x_2 + 0.15)^2 + (y_2 - 1.75)^2 = 4,$$

which solve to $x_2 = -\frac{3}{40} - \frac{21\sqrt{287/617}}{8}$ and $y_2 = \frac{7}{8} - \frac{9\sqrt{287/617}}{40}$.

Since $r(d') \leq 5$ and $\delta(d') > 0.11$, the following inequality holds, and thus d_2 and d' do not intersect: $(x_2 - (r(d') + \delta(d')))^2 + (y_2 - 0)^2 > (2 + r(d'))^2$.

As above, we use this fact to show that any disk $e \in D^-$ with $y(e) \geq 0$ and $x(e) \leq 0$ (that intersects both d' and d^*) must contain the point $q = (-0.15, 1.75)$.

Let d'' be the disk of radius 5 centered at $(5.11, 0)$. Notice that since e intersects d' it must also intersect d''. Let t' be the (relevant) mutual tangent to d'' and d^*, i.e., $t' : y =$

$\frac{400}{\sqrt{101121}}x + \frac{511}{\sqrt{101121}}$. It is easy to verify that the point q lies above t'. Now, let t be the line parallel to t' that passes through q, let $t_\perp$ be the line perpendicular to t that passes through q, and let $P = P(q, d^*)$ be the bisector between q and d^*.

We first observe that in the halfplane to the left of the y-axis, $t_\perp$ is above P. This can be verified by showing that for any point p on $t_\perp$ with $x(p) \leq 0$, we have that the distance between p and q is less than the distance between p and d^* (which is the distance between p and c^* minus 1).

If $c(e)$ is above $t_\perp$ then clearly e contains q (since e intersects d^*), so assume that $c(e)$ is below $t_\perp$. Our assumptions on e ($e \in D^-$, $r(e) > 2$, $c(e)$ is in the second quadrant) imply that $c(e)$ is above t. Now, if e intersects t at a point above q, then by the triangle inequality e contains q. Otherwise, since e intersects d'', e must intersect the clockwise arc of d_2 from c^* to q. But, then e contains q (since $r(e) > r(d_2) = 2$ and $c^* \notin e$).

$x(e) > 0$ and $r(e) \geq 5$.

Let d_5 be the disk of radius 5, with positive $x(d_5)$, that has $(2, 0)$ and $(-0.15, 1.75)$ on its boundary. If (x_5, y_5) denotes the center of d_5, then we have

$$(x_5 - 2)^2 + y_5^2 = 25, \qquad (x_5 + 0.15)^2 + (y_5 - 1.75)^2 = 25,$$

which solve to $x_5 = \frac{37}{40} + \frac{7\sqrt{18463/1537}}{8}$ and $y_5 = \frac{7}{8} + \frac{43\sqrt{18463/1537}}{40}$.

Since the distance between the centers of d_5 and d^* is greater than the sum of their radii, i.e., $(x_5)^2 + (y_5)^2 > (1 + 5)^2$, these disks do not intersect. Thus, using observation 2 and 3 as above, we have that e contains point $(2, 0)$ or point $(-0.15, 1.75)$.

$x(e) > 0$ and $r(e) < 5$.

Recall that $r(e) > 2$. Since $e \in D^-_{\leq 5}$, by the claim's assumption we have that $\delta(e) < 0.5$. Let d_2 be the disk of radius 2, with positive $x(d_2)$, that has $(2, 0)$ and $(-0.15, 1.75)$ on its boundary. If (x_2, y_2) denotes the center of d_2, then

$$(x_2 - 2)^2 + y_2^2 = 4, \qquad (x_2 + 0.15)^2 + (y_2 - 1.75)^2 = 4,$$

which solve to $x_2 = \frac{37}{40} + \frac{7\sqrt{1663/1537}}{8}$ and $y_2 = \frac{7}{8} + \frac{43\sqrt{1663/1537}}{40}$.

We claim that d_2 does not intersect the disk of radius 0.5 and center c^*, which we denote by $d_{0.5}$. This can be verified by showing that the distance between the centers of these disks is greater than the sum of their radii, that is, $x_2^2 + y_2^2 > (0.5 + 2)^2$. Notice that e intersects $d_{0.5}$ because $\delta(e) < 0.5$. Thus, again, using observations 2 and 3 we have that e contains point $(2, 0)$ or point $(-0.15, 1.75)$. ◀

Claims 9, 10, and 11 imply that if $D^-_{\leq 5}$ contains a disk with $\delta(\cdot) \geq 0.11$, or if $D^-_{\leq 20}$ contains a disk with $\delta(\cdot) \geq 0.5$, then there exists a set of four points that stabs D. It remains to prove our claim for the case where every disk in $D^-_{\leq 5}$ has $\delta(\cdot) < 0.11$ and every disk in $D^-_{\leq 20}$ has $\delta(\cdot) < 0.5$. To that end, we assume the base setting.

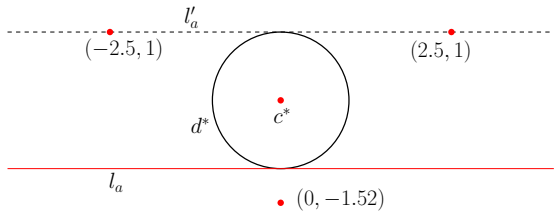

Figure 13 The 4 piercing points in this case are depicted in red.

In what follows we show that in this case D is stabbed by $(0, 0), (2.5, 1), (-2.5, 1)$, and $(0, -1.52)$. Here we assume w.l.o.g. that one of the tangents (ℓ_1) is as described in Section 4.1. See Figure 13.

▶ Claim 12. If for every disk $e_1 \in D^-_{\leq 5}$ we have $\delta(e_1) < 0.11$ and for every disk $e_2 \in D^-_{\leq 20}$ we have $\delta(e_2) < 0.5$, then the set $\{(0, 0), (2.5, 1), (-2.5, 1), (0, -1.52)\}$ stabs D.

Proof. We prove that any disk $e \in D^-$ whose center has positive x-coordinate is stabbed by at least one of the points $(2.5, 1)$ or $(0, -1.52)$. The case where e's center has negative x-coordinate is symmetric.

Let d_k be the disk of radius k having points $(0, -1.52)$ and $(2.5, 1)$ on its boundary and its center is below the line l that passes through points $(0, -1.52)$ and $(2.5, 1)$. Let V be the strip defined by the two lines perpendicular to l and passing through the points $(2.5, 1)$ and $(0, -1.52)$.

Consider the disk d_2 (i.e., $k = 2$), whose center (x_2, y_2) is below l that is obtained by the following equations

$$(x_2 - 2.5)^2 + (y_2 - 1)^2 = 4, \qquad x_2^2 + (y_2 + 1.52)^2 = 4, \qquad (c(e) \text{ below } l)$$

which solve to $x_2 = \frac{5}{4} + \frac{63\sqrt{\frac{8499}{109}}}{850}$ and $y_2 = \frac{-13}{50} - \frac{5\sqrt{\frac{8499}{109}}}{68}$.

We have that $\delta(d_2) = \sqrt{x_2^2 + y_2^2} - 2 > 0.11$, that is disk d_2 does not intersect the disk $d^*_{0.11}$ of radius 0.11 centered at the origin. By our assumptions any disk $e \in D^-_{\leq 5}$ intersects $d^*_{0.11}$. By Observations 2 and 3, we have that e (recall that all disks in D^- have radius at least 2) contains at least one of the points $(0, -1.52)$ or $(2.5, 1)$, where $d^*_{0.11}$, e, $(2.5, 1)$ and $(0, -1.52)$ play the role of η, ϵ, a and b, respectively.

Moreover, we have that $\delta(d_5) > 0.5$ (this can be verified as above by computing the location of the center of d_5 and its distance to the origin), that is disk d_5 does not intersect the disk $d^*_{0.5}$ of radius 0.5 centered at the origin. By our assumptions any disk $e \in D^-_{\leq 20}$ intersects $d^*_{0.5}$. By Observations 2 and 3, we have that e with $r(e) \geq 5$ contains at least one of the points $(0, -1.52)$ or $(2.5, 1)$, where $d^*_{0.5}$, e, $(2.5, 1)$ and $(0, -1.52)$ play the role of η, ϵ, a and b, respectively.

Finally, we have that $d_{20})$ does not intersect d^* (this can be verified as above). By Observations 2 and 3, we have that $e \in D^-$ with $r(e) \geq 20$ contains at least one of the points $(0, -1.52)$ or $(2.5, 1)$ (since e intersects d^*), where d^*, e, $(2.5, 1)$ and $(0, -1.52)$ play the role of η, ϵ, a and b, respectively.

For a disk $e \in D^-$ centered above the line containing $(-2.5, 1)$ and $(2.5, 1)$, the argument follows as the case where $r_{\min} \geq 4$.

Finally, the union of disks of radius 2 centered at points $(0, 0)$, $(2.5, 1)$, $(-2.5, 1)$, and $(0, -1.52)$ covers the region (below the line containing $(-2.5, 1)$ and $(2.5, 1)$, above the line containing $(0, -1.52)$ and $(2.5, 1)$, and above the line containing $(0, -1.52)$ and $(-2.5, 1)$) that is not considered by the above cases.

◀

5 Geometric Observations

In the following three observations, ℓ is a line and a and b are two points on ℓ. We think of ℓ as a directed line, such that a precedes b along ℓ. If an object lies to the left (right) of ℓ

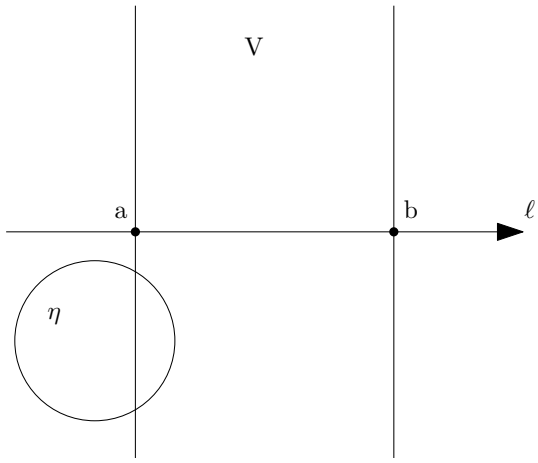

Figure 14 The setting for Observations 1-3.

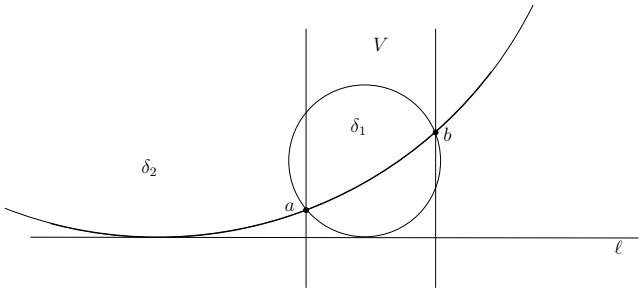

Figure 15 The setting for Observation 4.

(when traversing ℓ), then we say that it lies "above" ("below") ℓ. Let V be the strip that is defined by the two lines perpendicular to ℓ through a and b, respectively. Finally, let η be a disk with center below ℓ, such that (i) $\eta \cap \ell = \emptyset$ or η is tangent to the line segment ab, and (ii) $\eta \cap V \neq \emptyset$; see Figure 14.

▶ Observation 1. Let ϵ be a disk with center above ℓ. If $\epsilon \cap (\eta \cap V) \neq \emptyset$, then ϵ intersect the segment ab.

▶ Observation 2. Let ϵ be a disk with center above ℓ and not in V. If $\epsilon \cap (\eta \cap V) \neq \emptyset$, then ϵ contains a or b.

▶ Observation 3. Let δ be a disk tangent to a, b, and η, and let ϵ be a disk with center above ℓ and in V and with radius at least the radius of δ. If $\epsilon \cap \eta \neq \emptyset$, then ϵ contains a or b.

▶ Observation 4. Consider the setting depicted in Figure 15. Let

- ℓ be a horizontal line;
- a and b be two points above ℓ with a to the left of b;
- V be the vertical strip whose left side contains a and whose right side contains b;
- δ_1 and δ_2 be the two disks that have a and b on their boundary and are tangent to ℓ from above;
- $\delta \in \{\delta_1, \delta_2\}$;

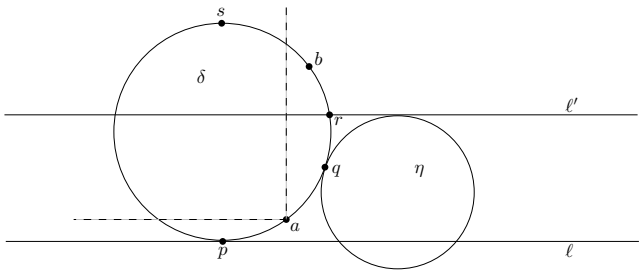

Figure 16 The setting for Observation 5.

If ϵ is a disk with center in V and above the center of δ that intersects ℓ, then ϵ contains a or b.

The following two observations (i.e., Observations 5 and 6) are somewhat more involved, so we present a proof to the former one. The proof to the latter one is similar.

▶ Observation 5. Consider the setting depicted in Figure 16. Let

- ℓ be a horizontal line;
- η be a disk that intersects ℓ and whose center is above ℓ;
- ℓ' be the line parallel to ℓ and tangent to η from above;
- δ be a disk that intersects ℓ' and is tangent to ℓ from above at some point p and is tangent to η from the left at some point q;
- r be the intersection point of ℓ' with the right boundary of δ;
- s be the highest point of δ;
- a be a point on the boundary of δ on the counterclockwise arc from p to q;
- b be a point on the boundary of δ on the counterclockwise arc from r to s.

If ϵ is a disk with center in the upper-left quadrant of a that intersects both ℓ and η, then ϵ contains a or b.

Proof. If ϵ contains a or b, then we are done, so assume that both a and b are not in ϵ. By Observation 7, we have that ϵ cannot interest ℓ at a point that belongs to the lower-right quadrant of a, and that ϵ cannot interest η at a point that belongs to the lower-right quadrant of a. We distinguish between two cases according to the location of $c(\epsilon)$, the center of ϵ.

- $c(\epsilon)$ is in the upper-right quadrant of b (this is only possible if b is to the left of a). By Observation 7, we have that ϵ must interest ℓ at a point with x-coordinate between the x-coordinate of a and the x-coordinate of b, but this implies that ϵ intersects δ more than twice, which is of course impossible.
- Otherwise ($c(\epsilon)$ is not in the upper-right quadrant of b). By Observation 7, and since ϵ interests η, we have that ϵ intersects δ at a point on the boundary of δ on the counterclockwise arc from a to b. However, since ϵ needs to intersect ℓ to the left of a, we have that ϵ and δ intersect more than twice, which again is impossible.

◀

▶ **Corollary 4.** *Given the setting for Observation 5, let η' be a disk that is contained in η. If ϵ is a disk with center in the upper-left quadrant of a that intersects both ℓ and η', then ϵ contains a or b.*

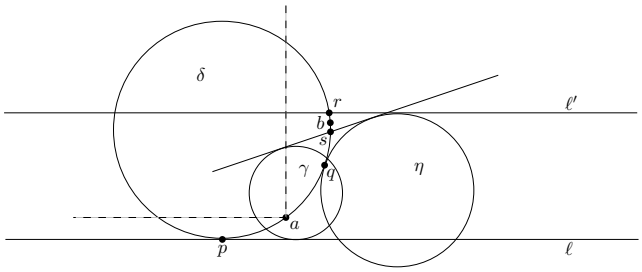

Figure 17 The setting for Observation 6.

▶ Observation 6. Consider the setting depicted in Figure 17. Let

- ℓ be a horizontal line;
- η be a disk that intersects ℓ and whose center is above ℓ;
- ℓ' be the line parallel to ℓ and tangent to η from above;
- δ be a disk that intersects ℓ' and is tangent to ℓ from above at some point p and is tangent to η from the left at some point q;
- r be the intersection of ℓ' with the right boundary of δ;
- γ be a disk that does not intersect ℓ', such that γ is tangent to ℓ from above and its center is to the left of η.
- s be the right intersection point of δ and the upper mutual tangent of η and γ.
- a be a point on the boundary of δ on the counterclockwise arc from p to q;
- b be a point on the boundary of δ on the counterclockwise arc from s to r.

If ϵ is a disk with center in the upper-left quadrant of a that intersects ℓ, η, and γ, then ϵ contains a or b.

▶ Observation 7. Let p be a point in the plane. Let δ be a disk with center c in the upper-left quadrant of p. If δ intersects the lower-right quadrant of p, then δ contains p.

Proof. Assume δ intersects the lower-right quadrant of p. Then, δ's boundary intersects the upper boundary or the left boundary of the lower-right quadrant of p. Assume w.l.o.g. that δ's boundary intersects the left boundary at a point x. We have by the triangle inequality that $|cx| > |cp|$, since $\angle(cpx) > 90°$. Thus, δ contains p. ◀

References

1. L. Danzer. Zur Lösung des Gallaischen Problems über Kreisscheiben in der Euklidischen Ebene. *Studia Scientiarum Mathematicarum Hungarica*, 21(1-2):111–134, 1986.
2. Branko Grünbaum. On intersections of similar sets. *Portugal. Math.*, 18:155–164, 1959.
3. H. Hadwiger and H. Debrunner. Ausgewählte Einzelprobleme der kombinatorischen Geometrie in der Ebene. *Enseignement Math. (2)*, 1:56–89, 1955.
4. Sariel Har-Peled, Haim Kaplan, Wolfgang Mulzer, Liam Roditty, Paul Seiferth, Micha Sharir, and Max Willert. Stabbing pairwise intersecting disks by five points. *Proc. 29th International Symposium on Algorithms and Computation (ISAAC)*, 50:1–50:12, 2018.
5. Eduard Helly. Über Mengen konvexer Körper mit gemeinschaftlichen Punkten. *Jahresbericht der Deutschen Mathematiker-Vereinigung*, 32:175–176, 1923.
6. Eduard Helly. Über Systeme von abgeschlossenen Mengen mit gemeinschaftlichen Punkten. *Monatshefte für Mathematik*, 37(1):281–302, 1930.

7 Johann Radon. Mengen konvexer Körper, die einen gemeinsamen Punkt enthalten. *Mathematische Annalen*, 83(1):113–115, 1921.

8 Lajos Stachó. Über ein Problem für Kreisscheibenfamilien. *Acta Scientiarum Mathematicarum (Szeged)*, 26:273–282, 1965.

9 Lajos Stachó. A solution of Gallai's problem on pinning down circles. *Mat. Lapok*, 32(1-3):19–47, 1981/84.